Teaching Therapy

by Christina Kanaria

Τετράδιο πρώτης αριθμησης

1	ένα	2	δύο	3	τρία	4	τέσσερα	5	πέντε
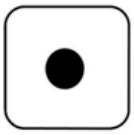		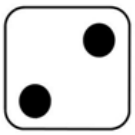		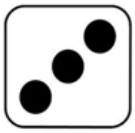		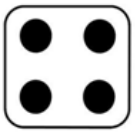		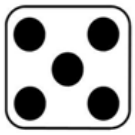	

6	έξι	7	επτά	8	οκτώ	9	εννιά	10	δέκα
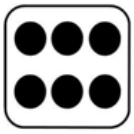		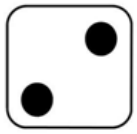 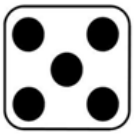		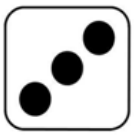 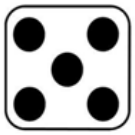		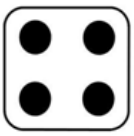 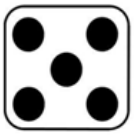		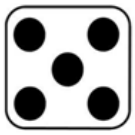 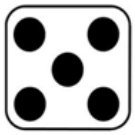	

1

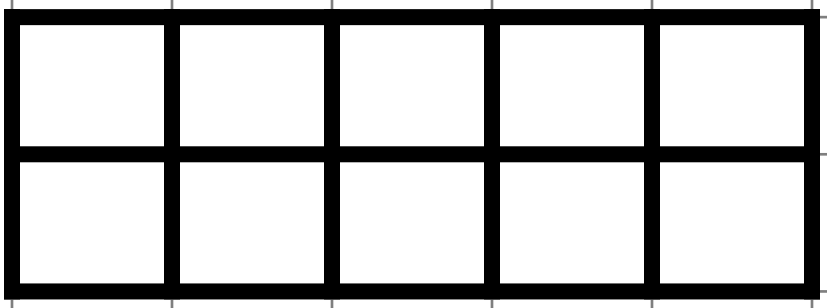

ένα

1

1

1

1

1

1

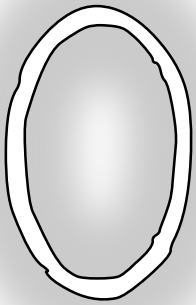

μηδέν

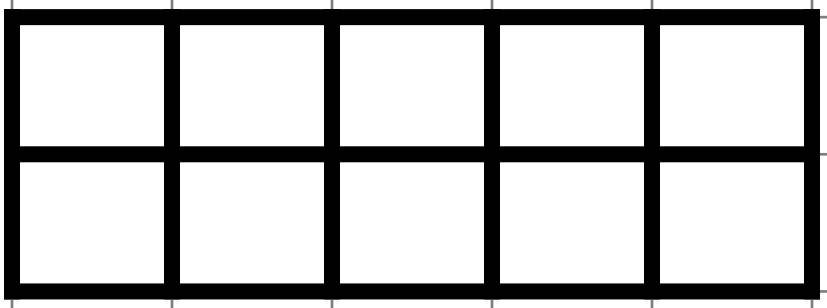

0

0

0

0

0

2

δύο

2

2

2

2

2

3

τρία

3

3

3

3

3

4

τέσσερα

4

4

4

4

4

5

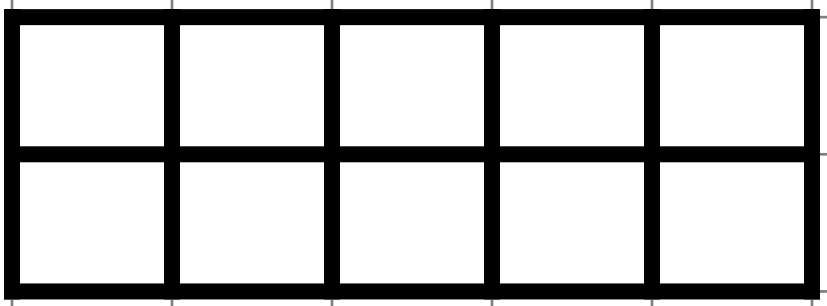

πέντε

5

5

5

5

5

6

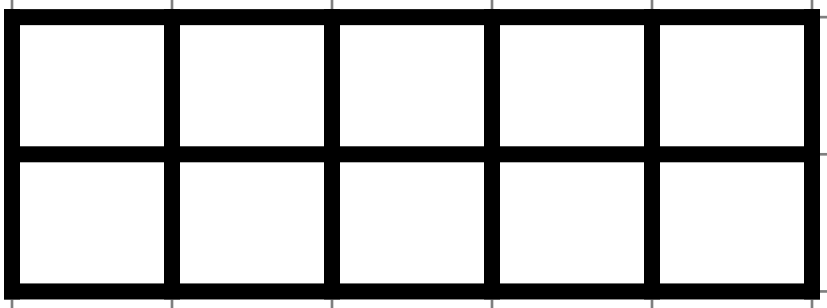

έξι

6

6

6

6

6

7

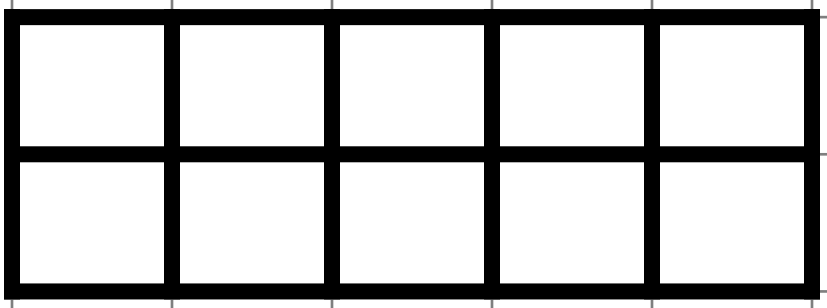

επτά

7

7

7

7

7

8

ΟΚΤώ

8

8

8

8

8

8

9

εννιά

9

9

9

9

9

10

δέκα

10

10

10

10

10

Μέτρησε και γράψε πόσα είναι:

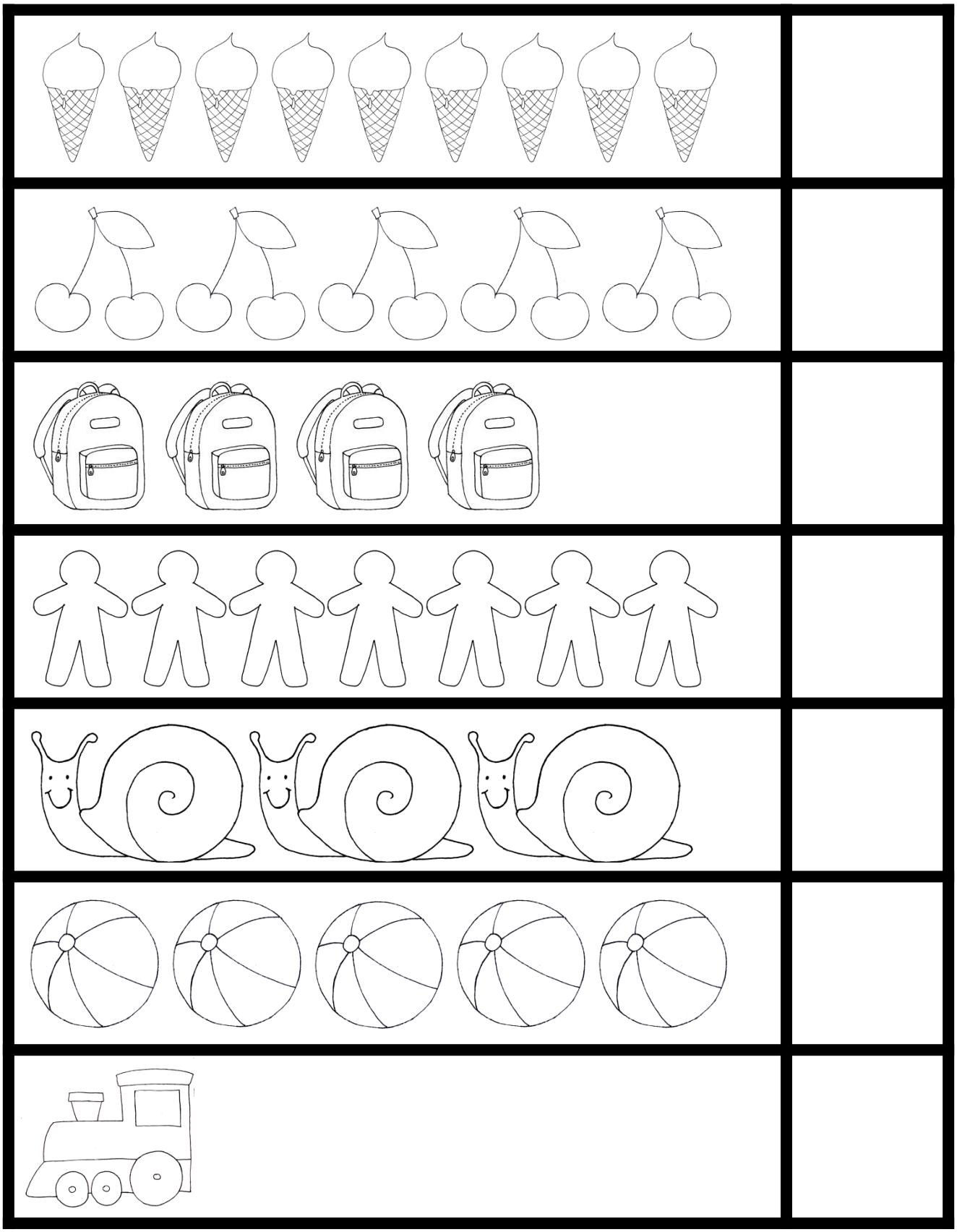

Μέτρησε και γράψε πόσα είναι:

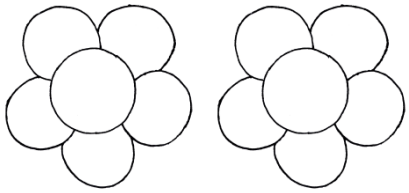	
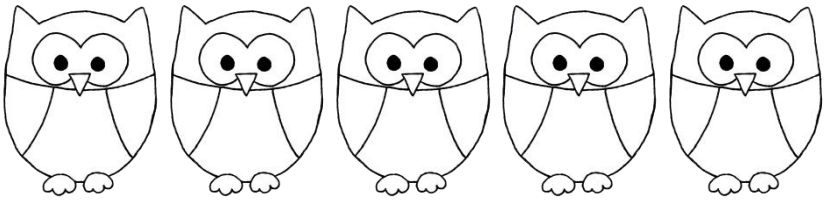	
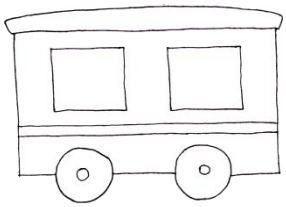	
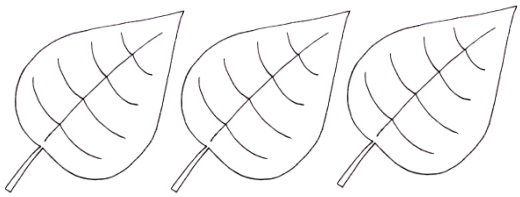	
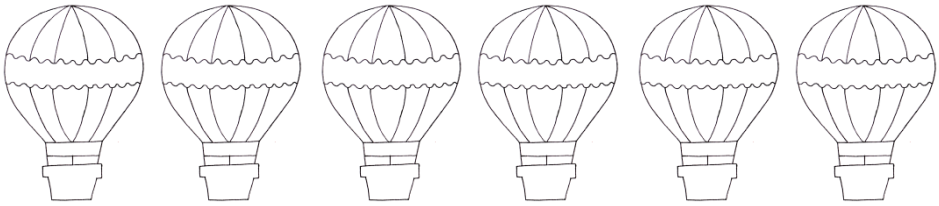	
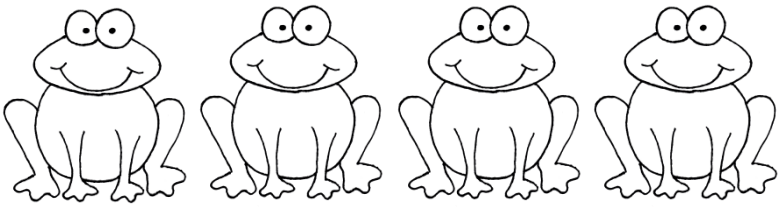	
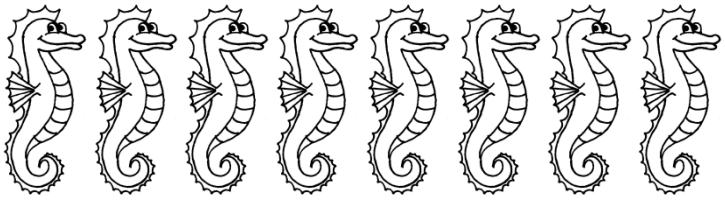	

Κύκλωσε τον μεγαλύτερο αριθμό ανά σειρά:

0	5	1	10
4	6	9	2
7	3	8	4
8	0	3	2
3	2	1	0
10	7	9	8
9	6	2	5

Μέτρησε και ένωσε:

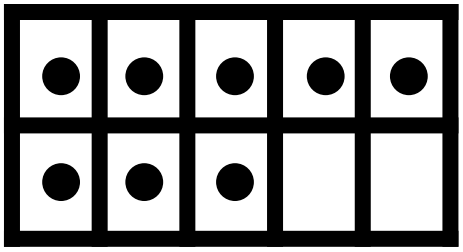

1

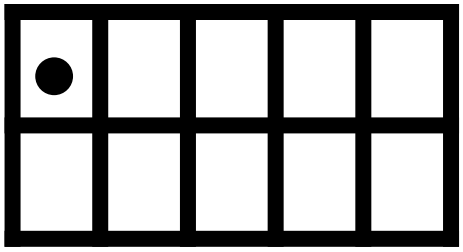

3

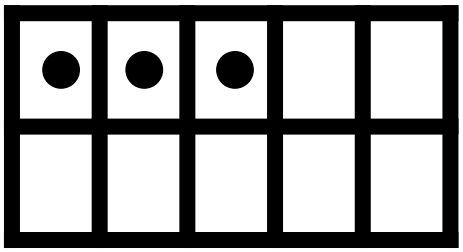

5

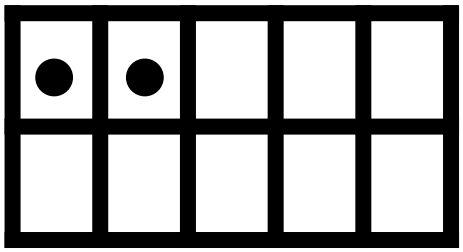

8

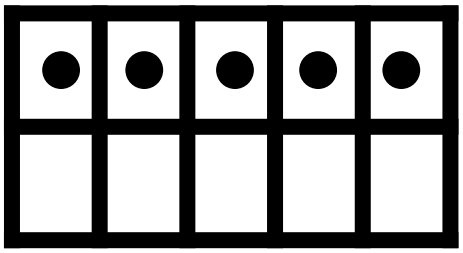

10

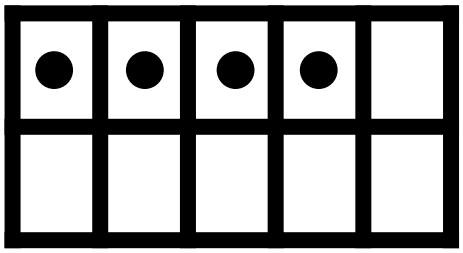

2

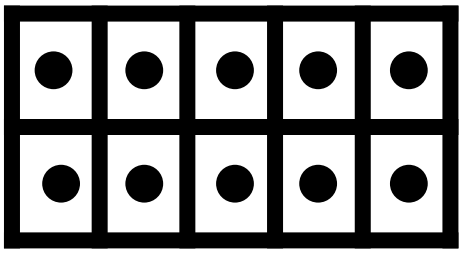

6

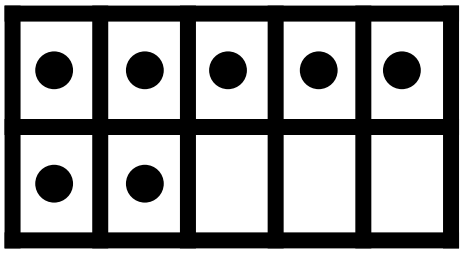

4

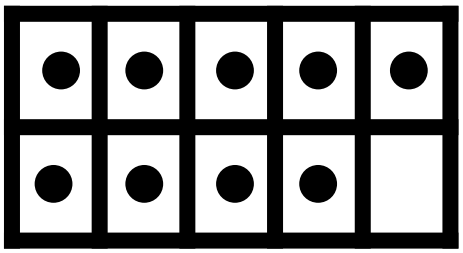

9

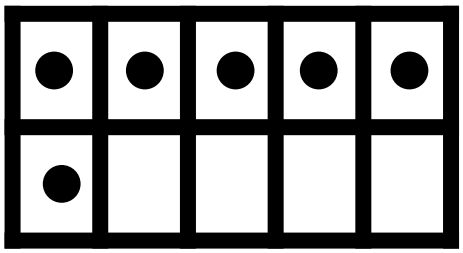

7

Κύκλωσε τον μικρότερο αριθμό ανά σειρά:

0	7	5	8
6	2	1	7
7	4	2	9
4	1	0	2
6	2	3	9
3	4	1	5
2	1	6	9

Συμπλήρωσε τους αριθμούς στις σκάλες:

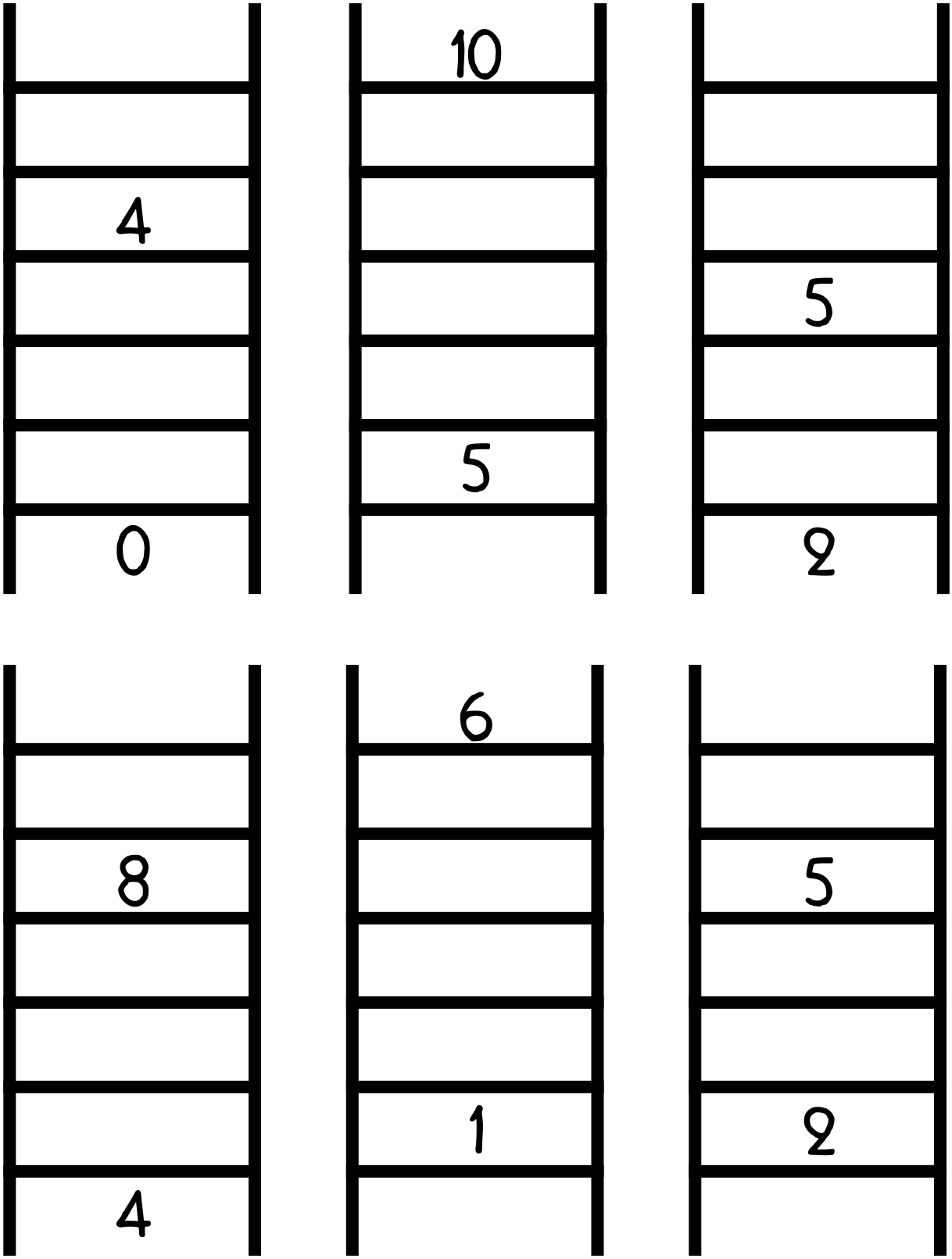

Χρωμάτισε όσα κουτάκια λέει ο αριθμός:

5										
2										
10										
7										
9										
4										
8										
3										
1										
6										

Βρες τον αριθμό που βρίσκεται μεταξύ των άλλων δύο:

2		4
7		9
0		2
4		6
8		10

9		11
1		3
5		7
6		8
3		5

Γράψε τους αριθμούς που λείπουν:

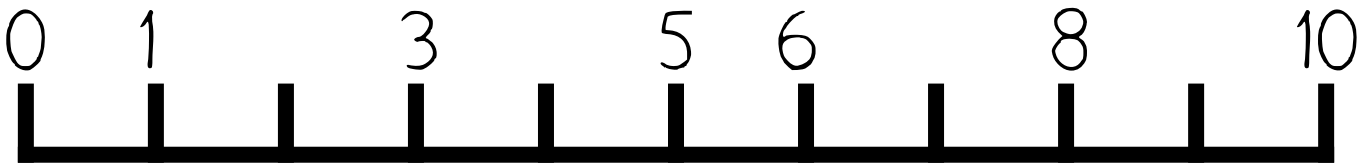

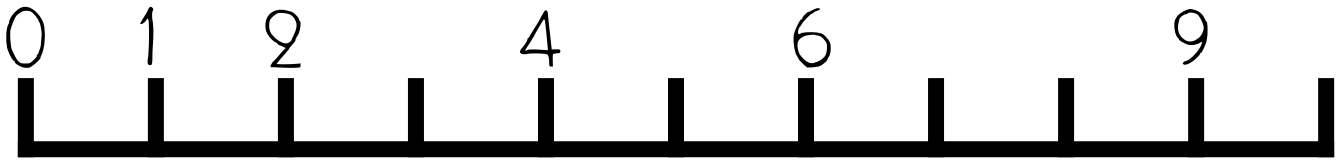

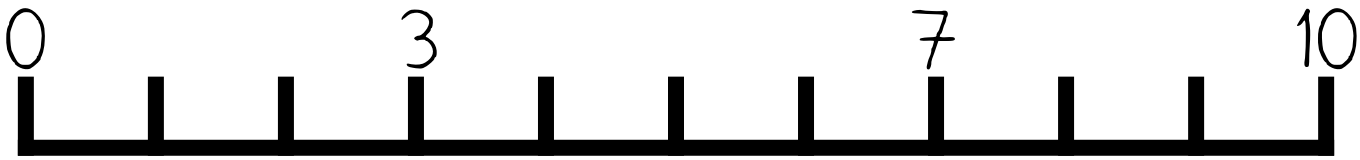

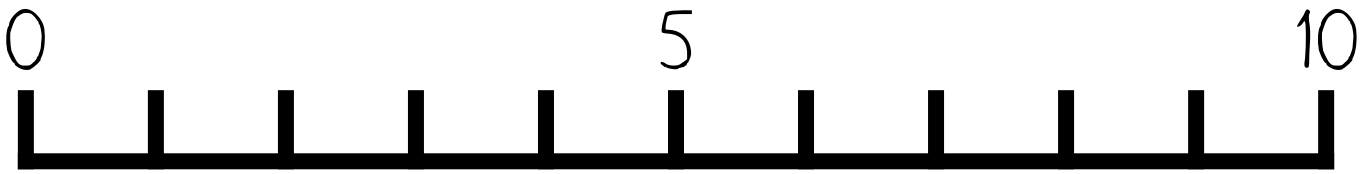

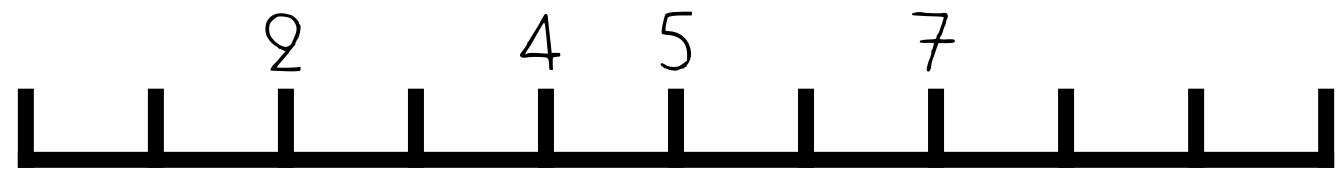

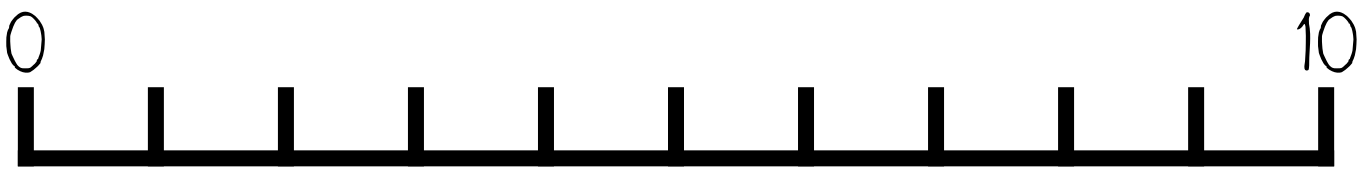

Συμπλήρωσε τον πίνακα:

1		ένα	
4		.....	
2		.....	
5		.....	
3		.....	
7		.....	
9		.....	
6		.....	
10		.....	
8		.....	

Γράψε τους αριθμούς που λείπουν:

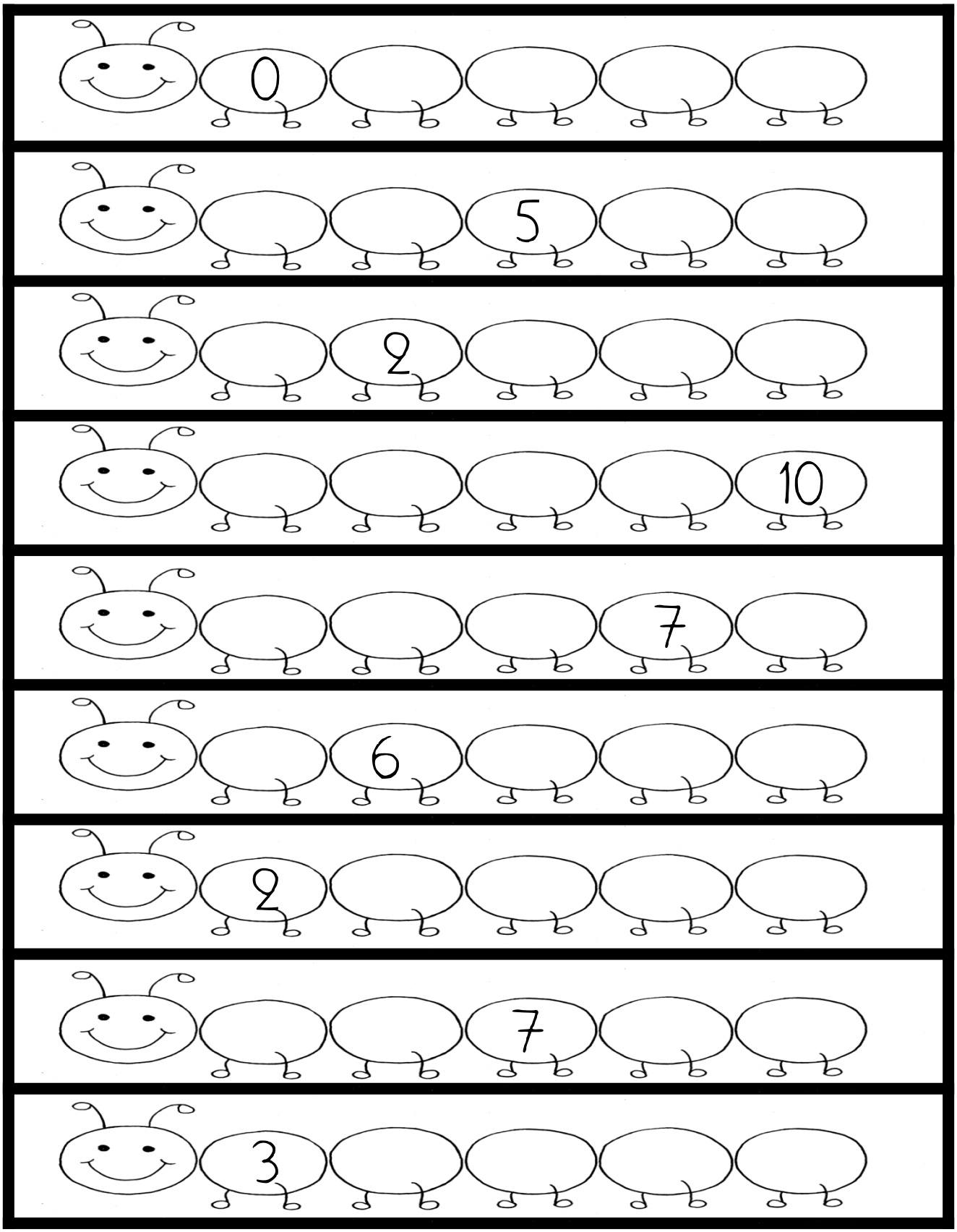

Μέτρησε και γράψε πόσα είναι:

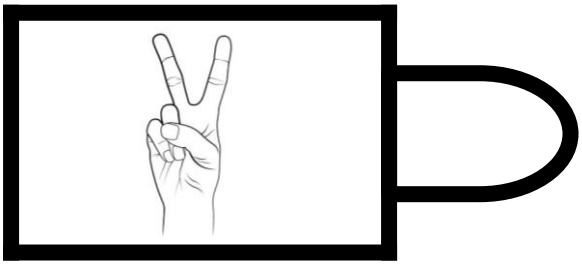

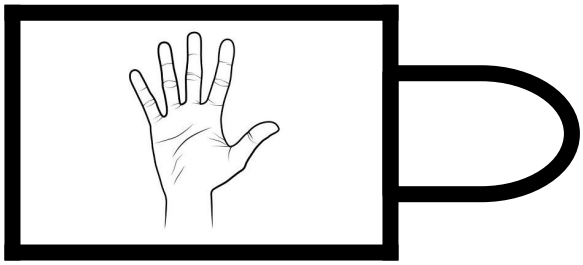

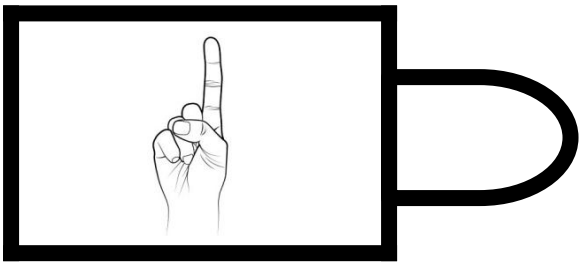

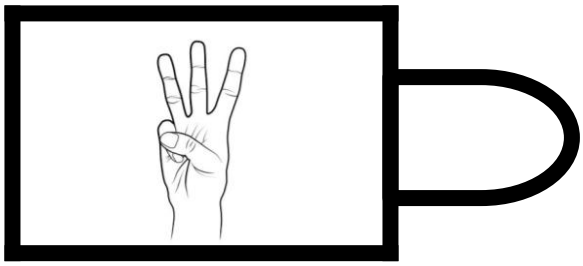

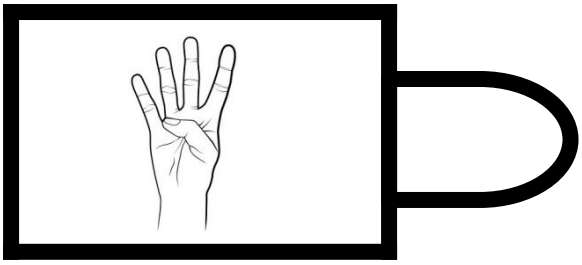

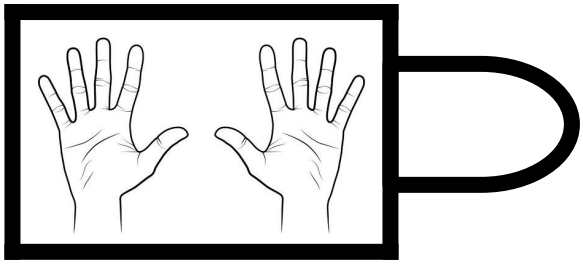

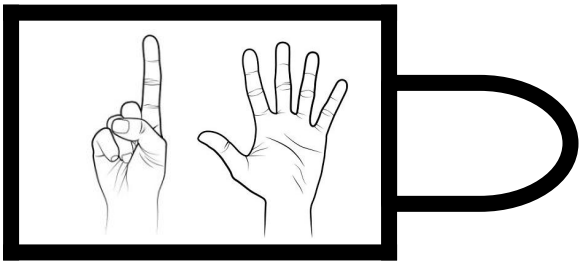

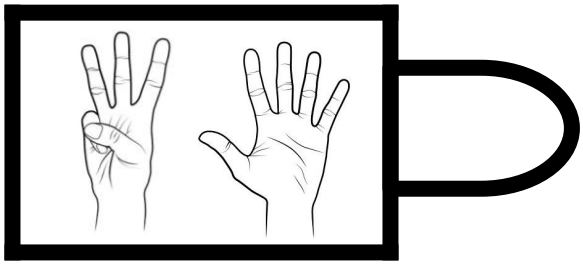

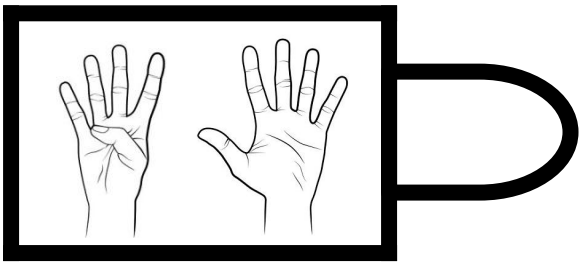

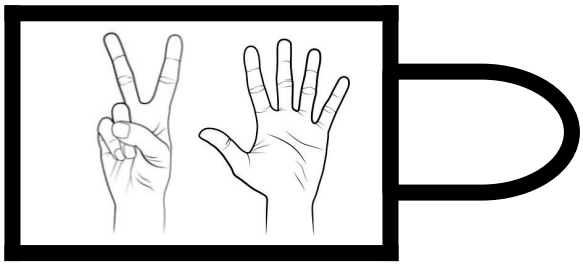

Βάλε τους αριθμούς από τον μικρότερο στον μεγαλύτερο:

5	2	7			
1	9	6			
3	7	2			
9	4	5			
7	1	10			

Φτιάξε γραμμές στους άβακες:

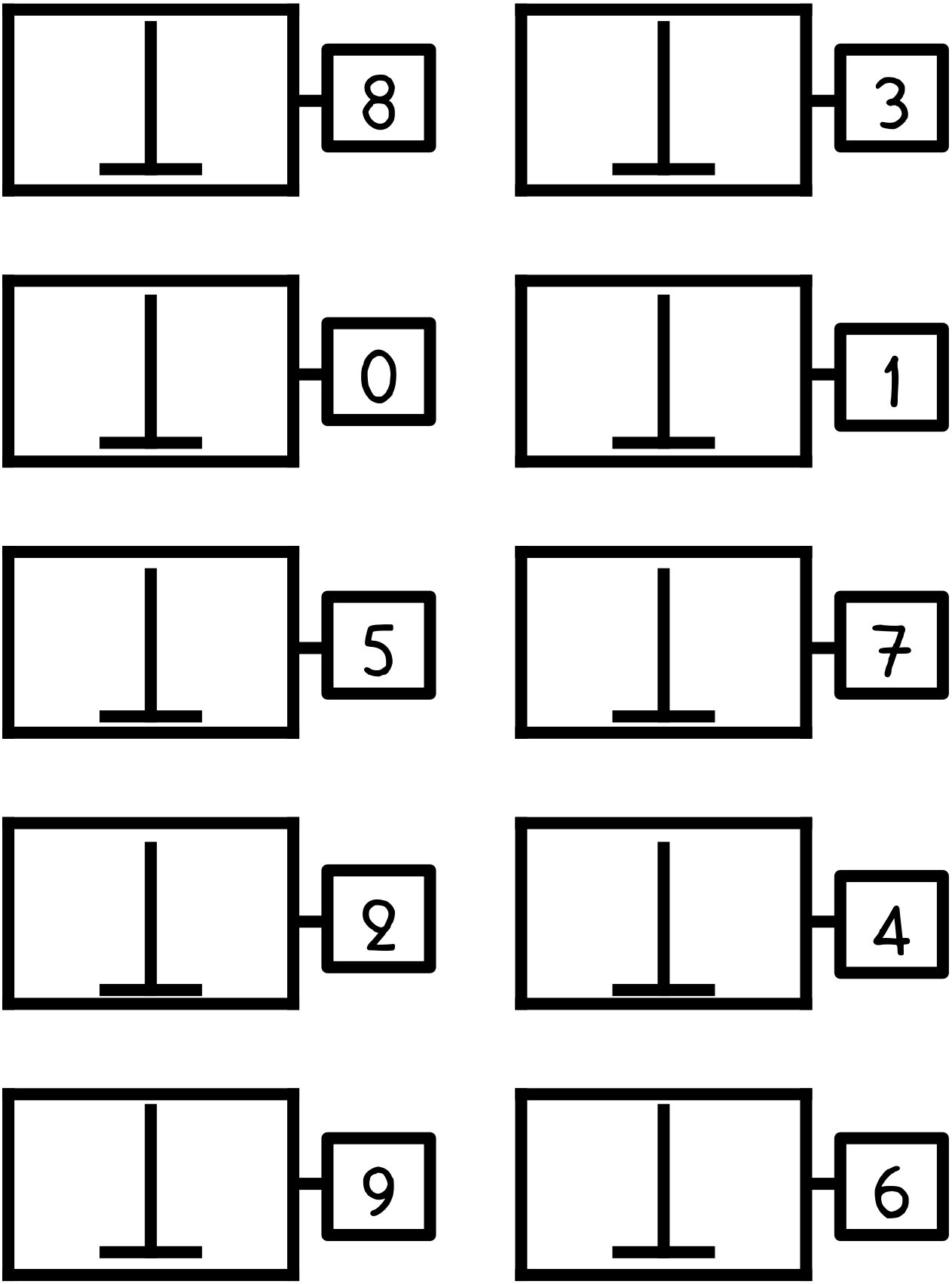

Βρες τον προηγούμενο και τον επόμενο αριθμό:

	5			4	
	8			2	
	1			9	
	3			7	
	6			8	

11

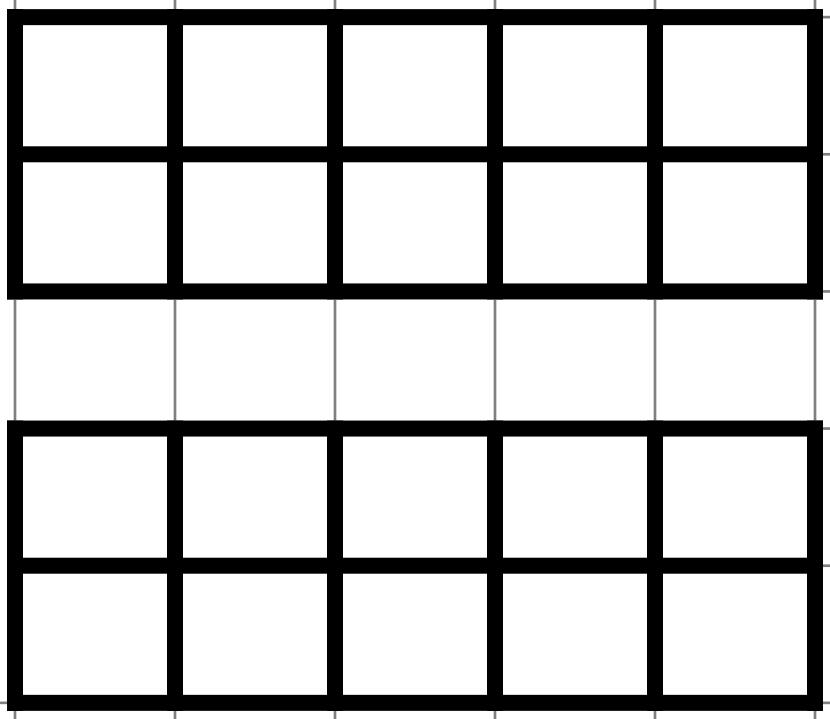

έντεκα

11

11

11

12

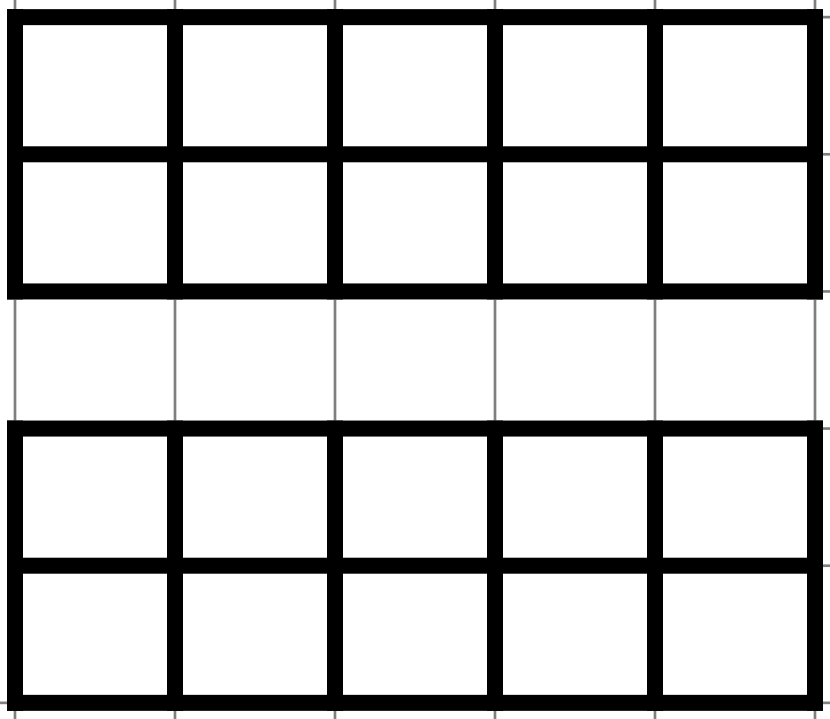

δώδεκα

12

12

12

13

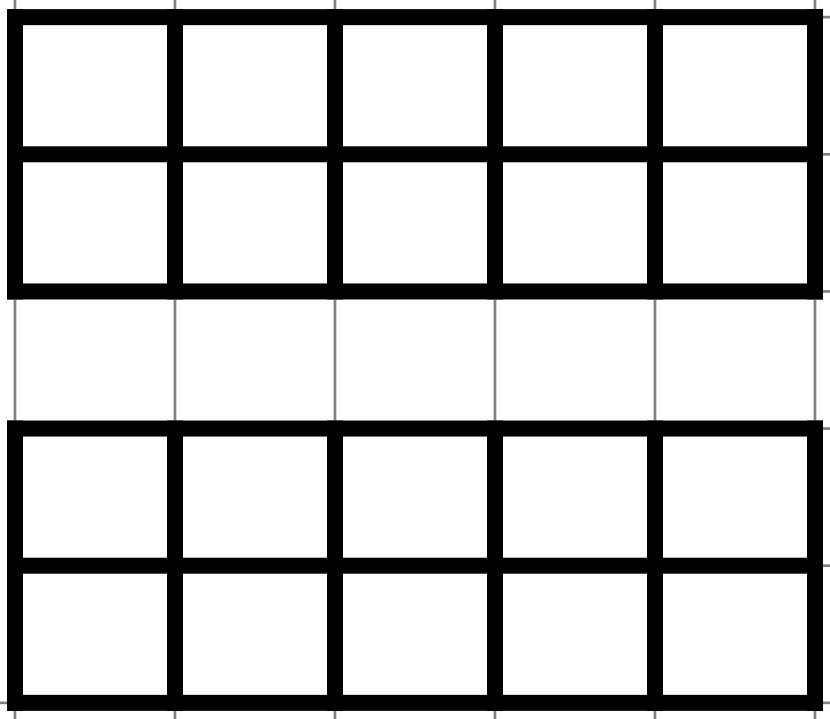

δεκατρία

13

13

13

14

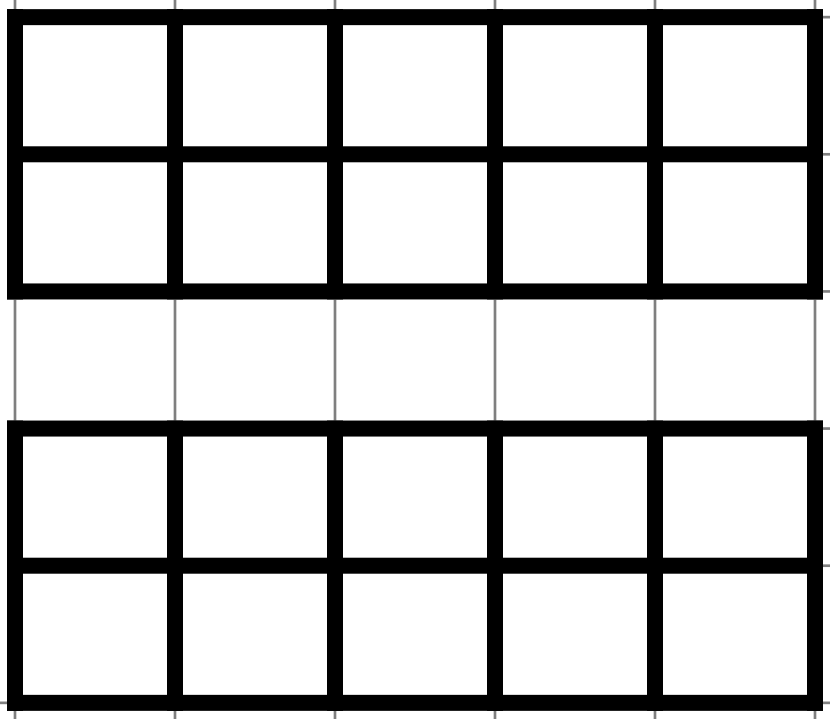

δεκατέσσερα

14

14

14

15

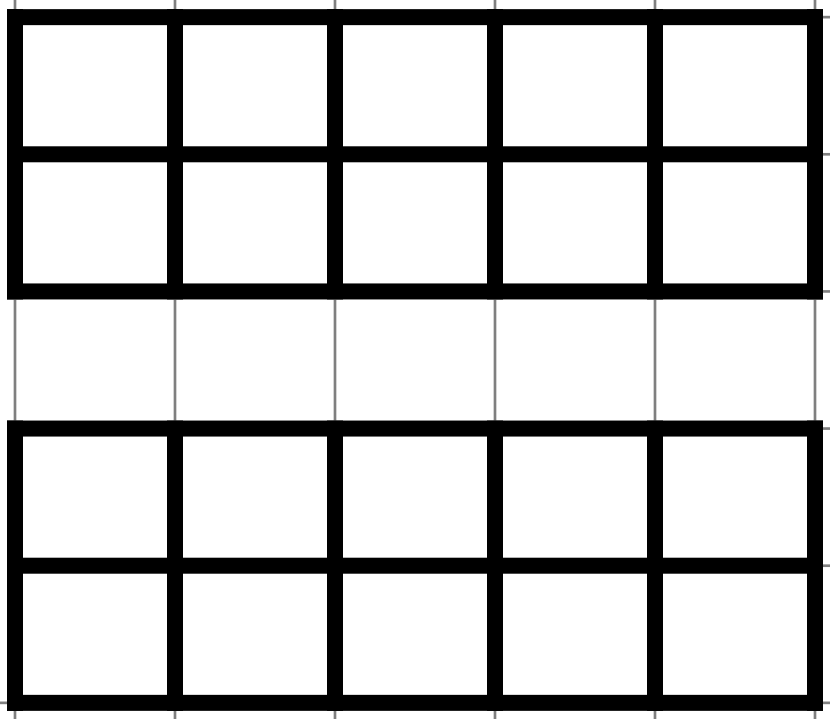

δεκαπέντε

15

15

15

16

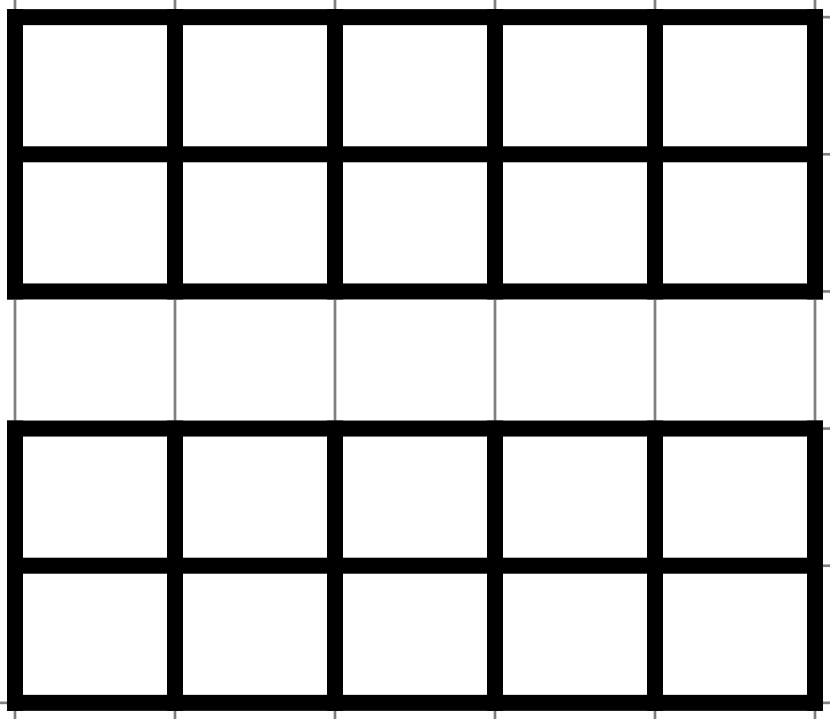

δεκαέξι

16

16

16

17

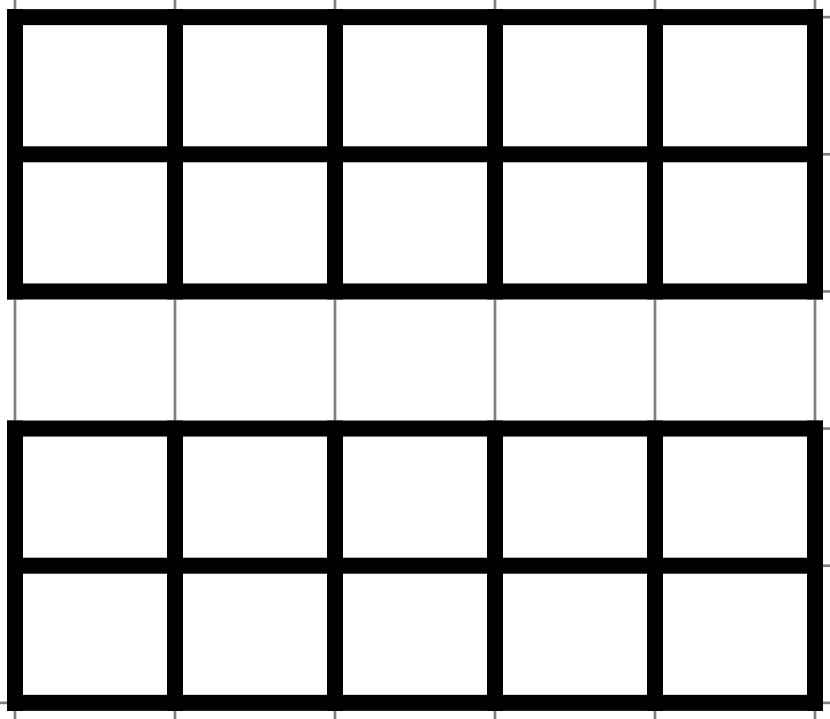

δεκαεπτά

17

17

17

18

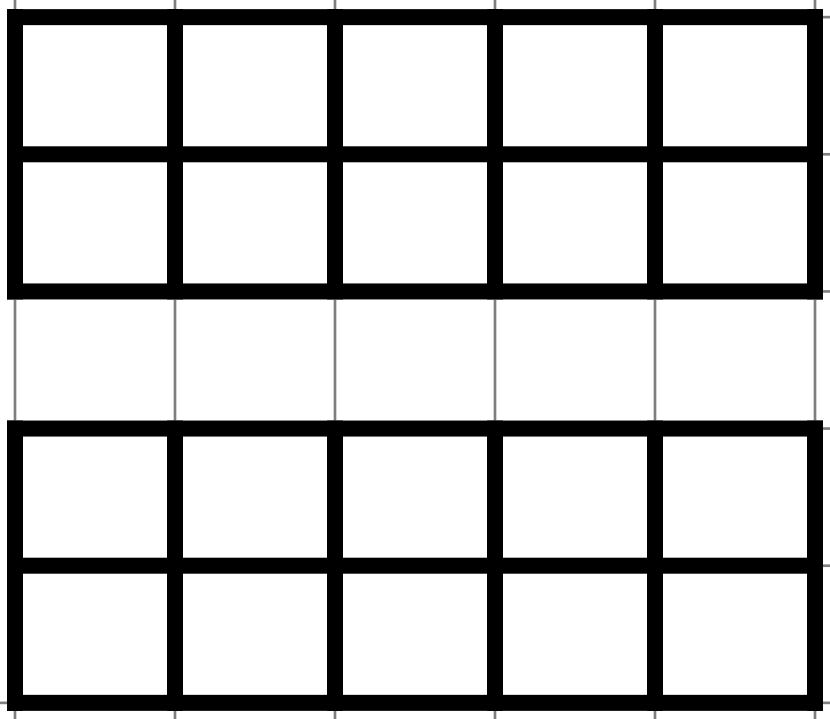

δεκαοκτώ

18

18

18

19

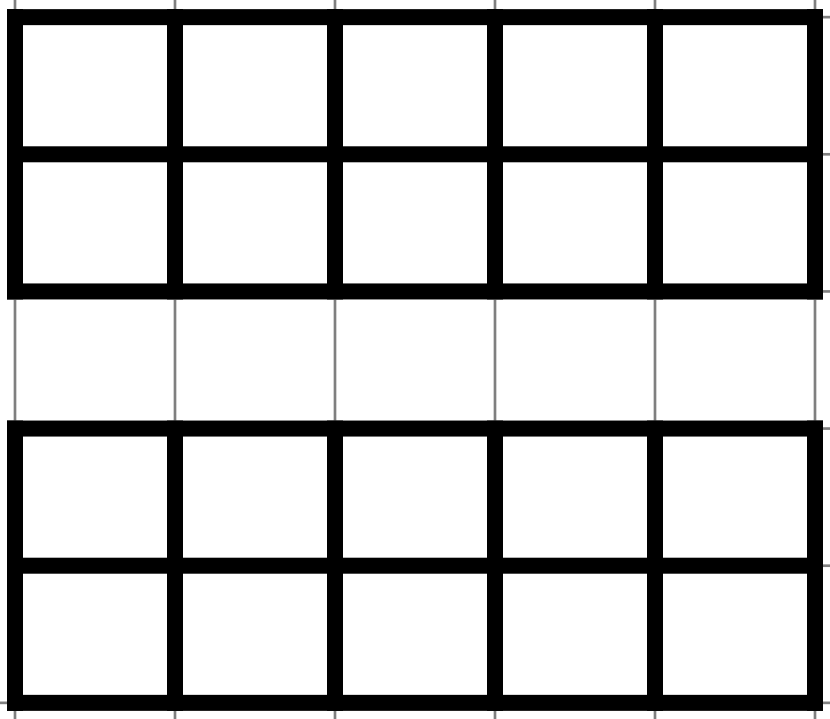

δεκαεννιά

19

19

19

20

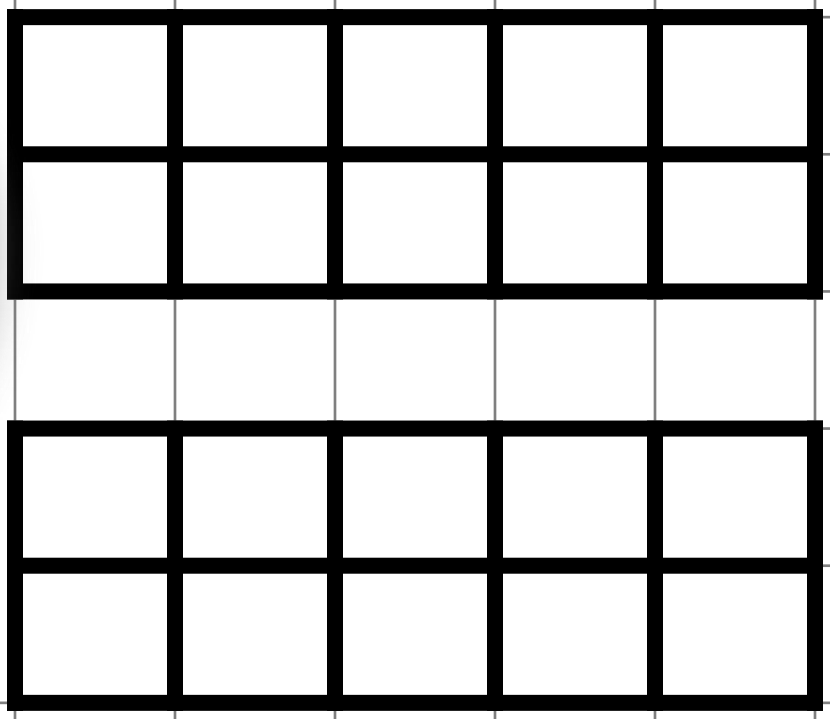

είκοσι

20

20

20

Χρωμάτισε όσα κουτάκια λέει ο αριθμός:

10

18

11

16

13

Μέτρησε και γράψε πόσα είναι:

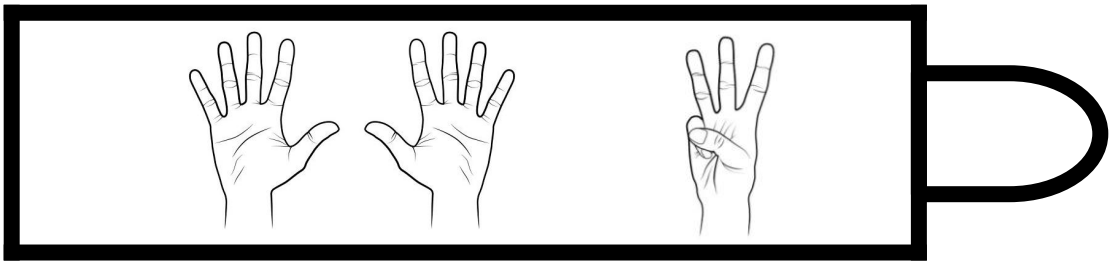

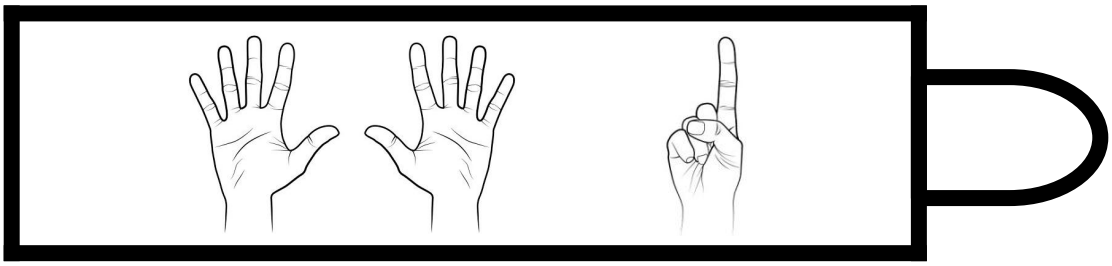

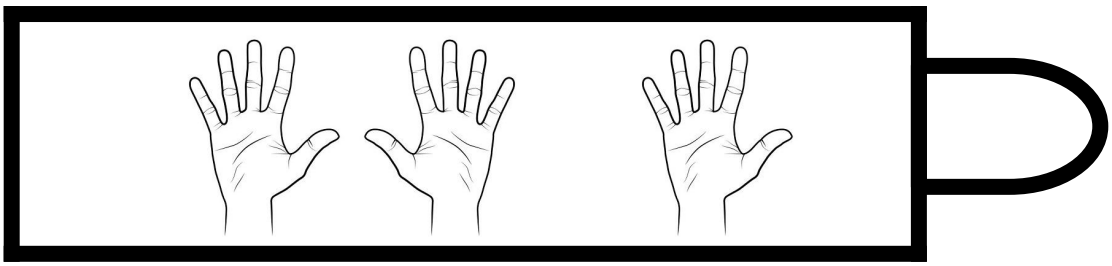

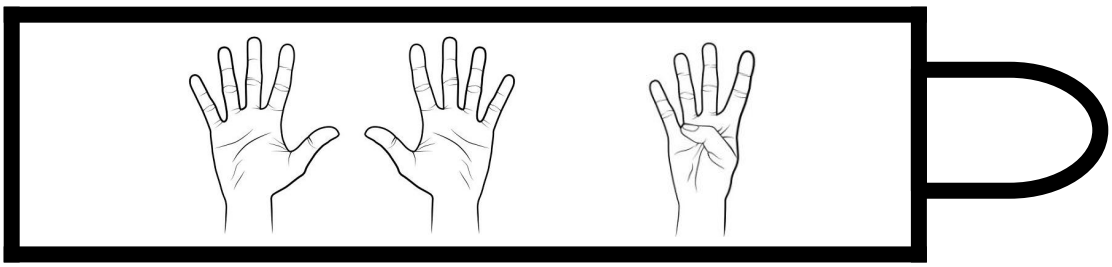

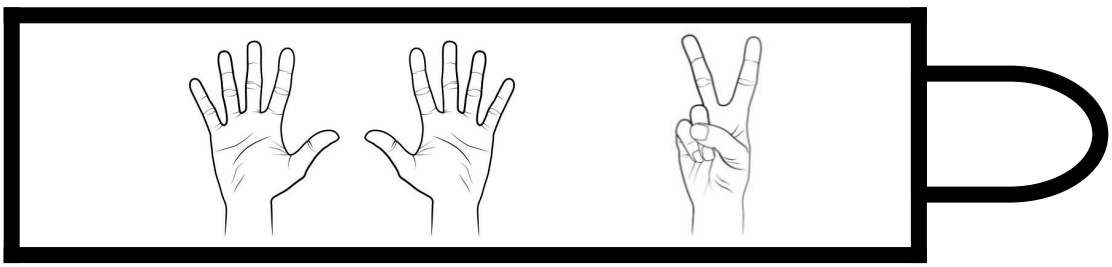

Χρωμάτισε όσα κουτάκια λέει ο αριθμός:

12

17

15

19

14

Κύκλωσε τον μικρότερο αριθμό ανά σειρά:

13	14	20	11
12	15	17	19
11	19	16	15
15	20	16	18
19	14	11	13
18	17	13	12
16	12	14	11

Βρες τον προηγούμενο και τον επόμενο αριθμό:

	11	
	19	
	16	
	14	
	17	

	13	
	18	
	12	
	10	
	15	

Γράψε τους αριθμούς που λείπουν:

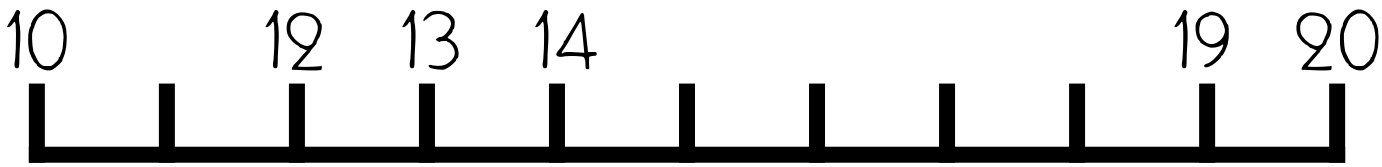

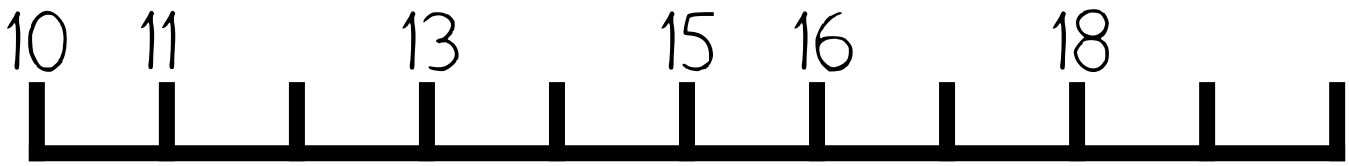

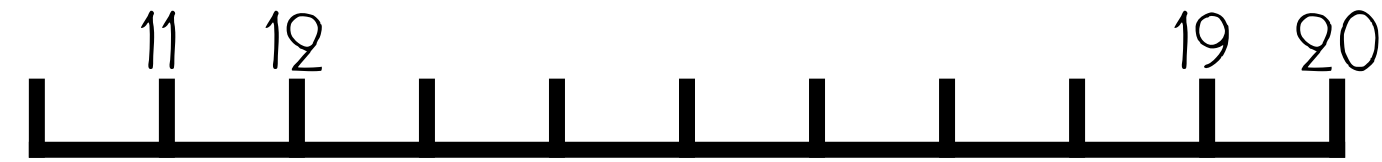

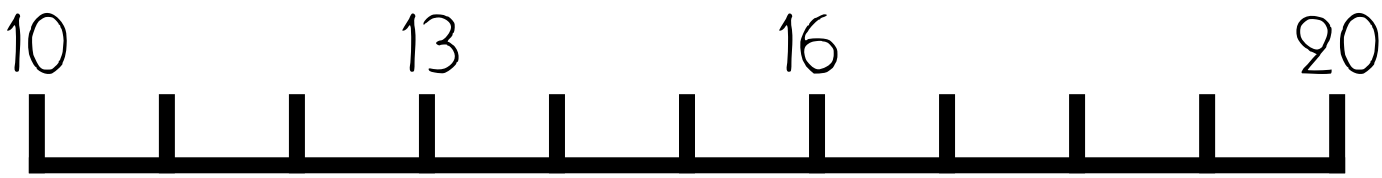

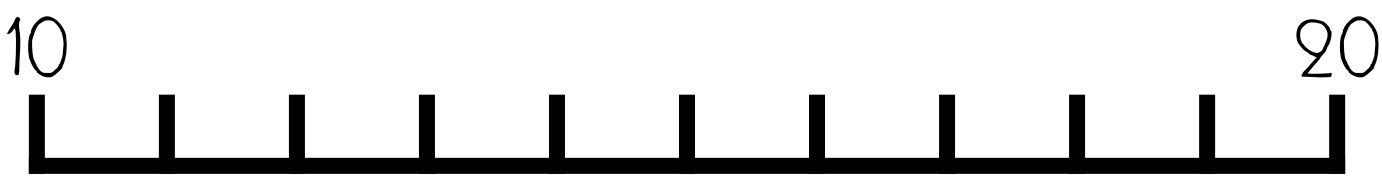

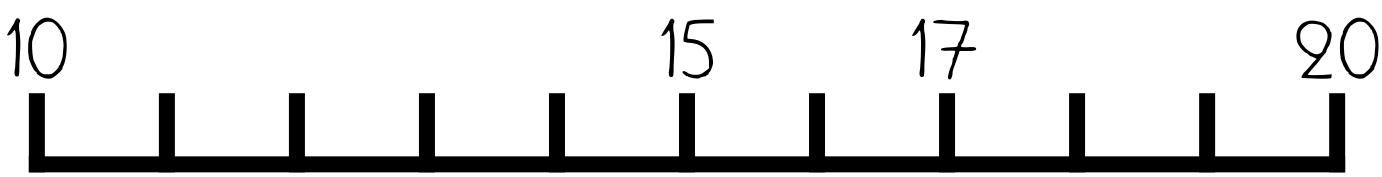

Βάλε τους αριθμούς από τον μικρότερο στον μεγαλύτερο:

20	10	15	—			
17	16	19	—			
11	12	10	—			
18	15	17	—			
13	19	14	—			

Συμπλήρωσε τον πίνακα:

15	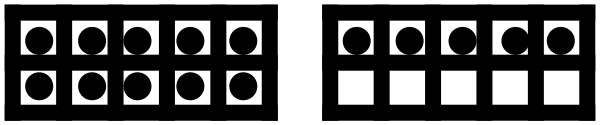	δεκαπέντε
13	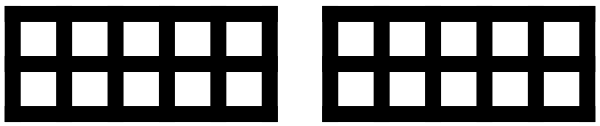	.....
11	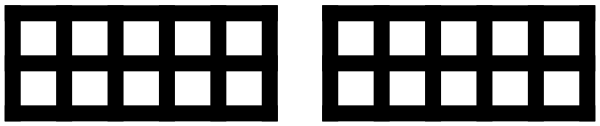	.....
14	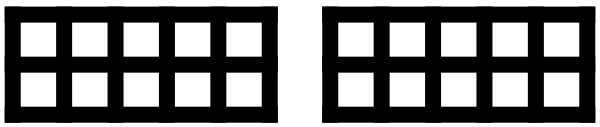	.....
18	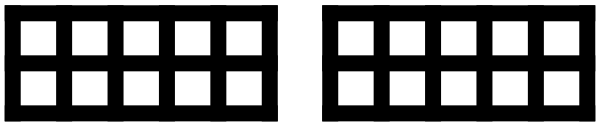	.....
20	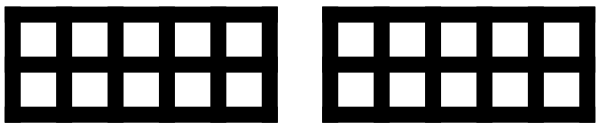	.....
12	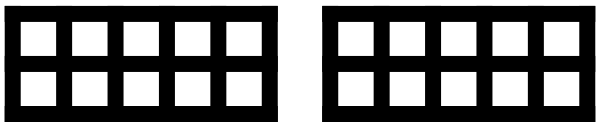	.....
17	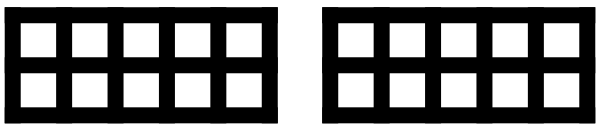	.....
16	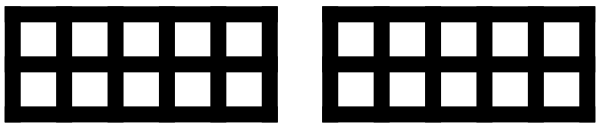	.....
19	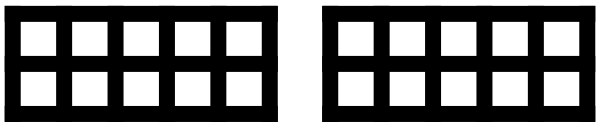	.....

Κύκλωσε τον μεγαλύτερο αριθμό ανά σειρά:

19	18	10	20
15	19	14	12
13	17	12	14
18	11	20	13
14	17	16	19
11	14	20	19
13	15	17	16

Μέτρησε και γράψε τον αριθμό:

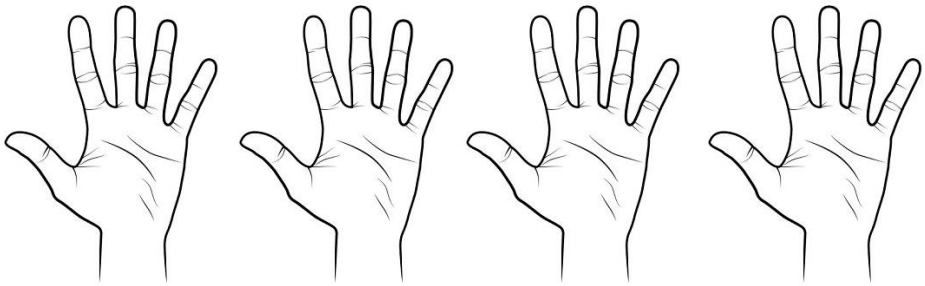

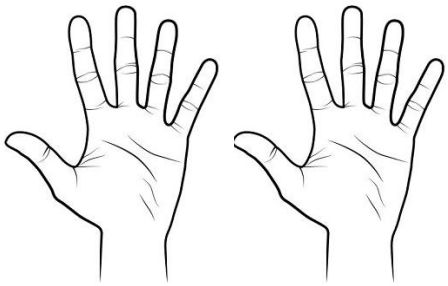

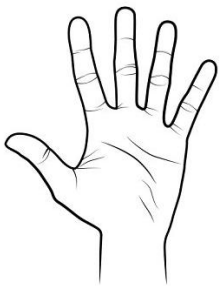

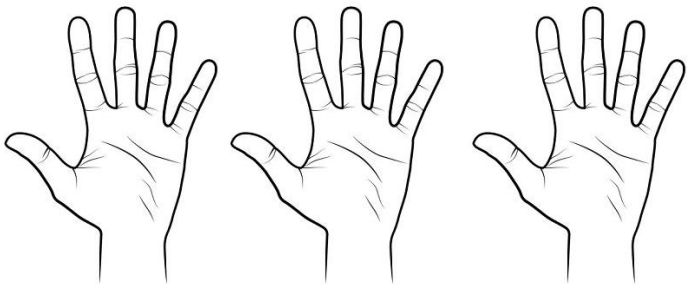

Γράψε τους αριθμούς που λείπουν:

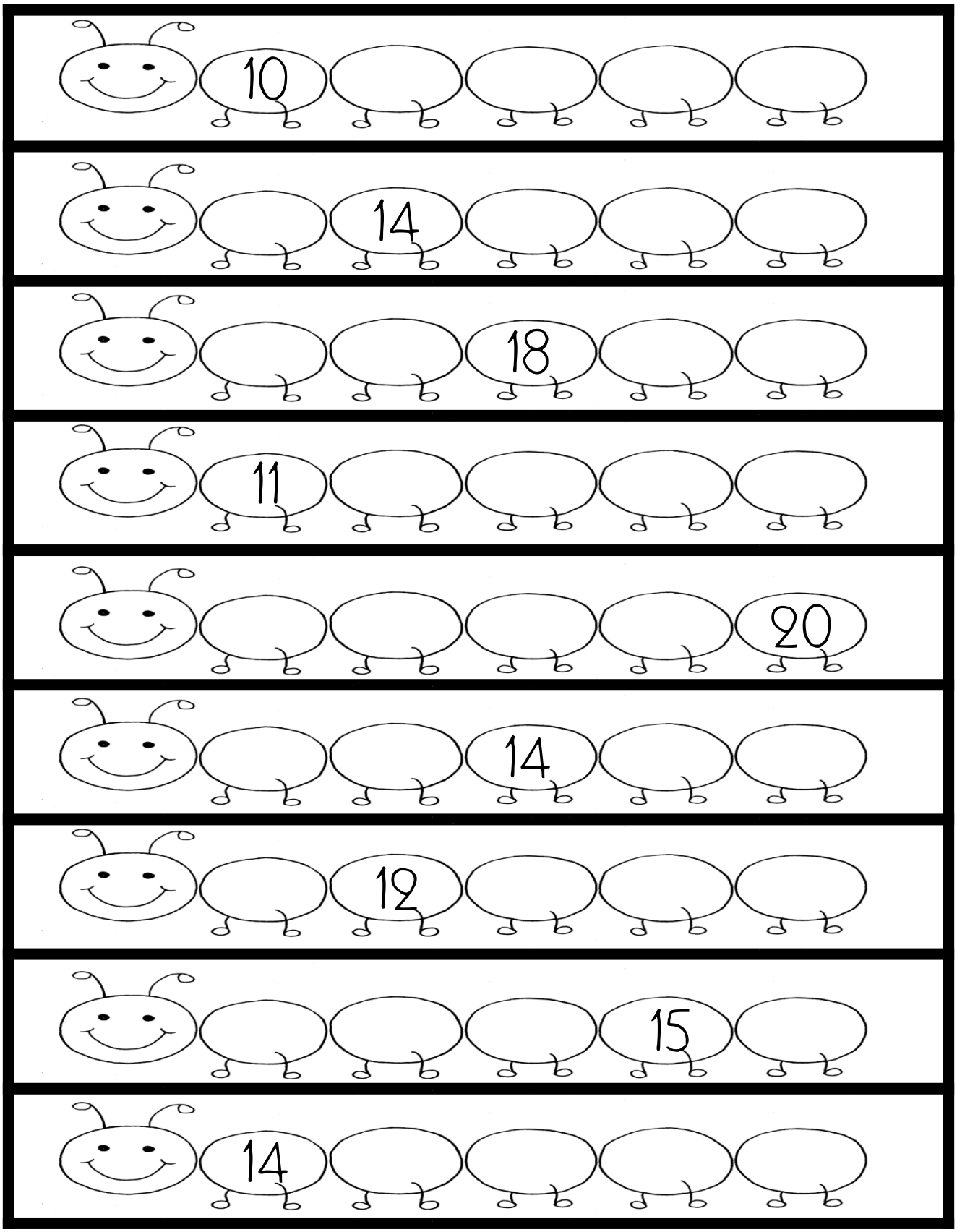

Βρες τον αριθμό που βρίσκεται μεταξύ των άλλων δύο:

15		17
10		12
18		20
13		15
11		13

17		19
12		14
16		18
14		16
19		21

Συμπλήρωσε τους αριθμούς στις σκάλες:

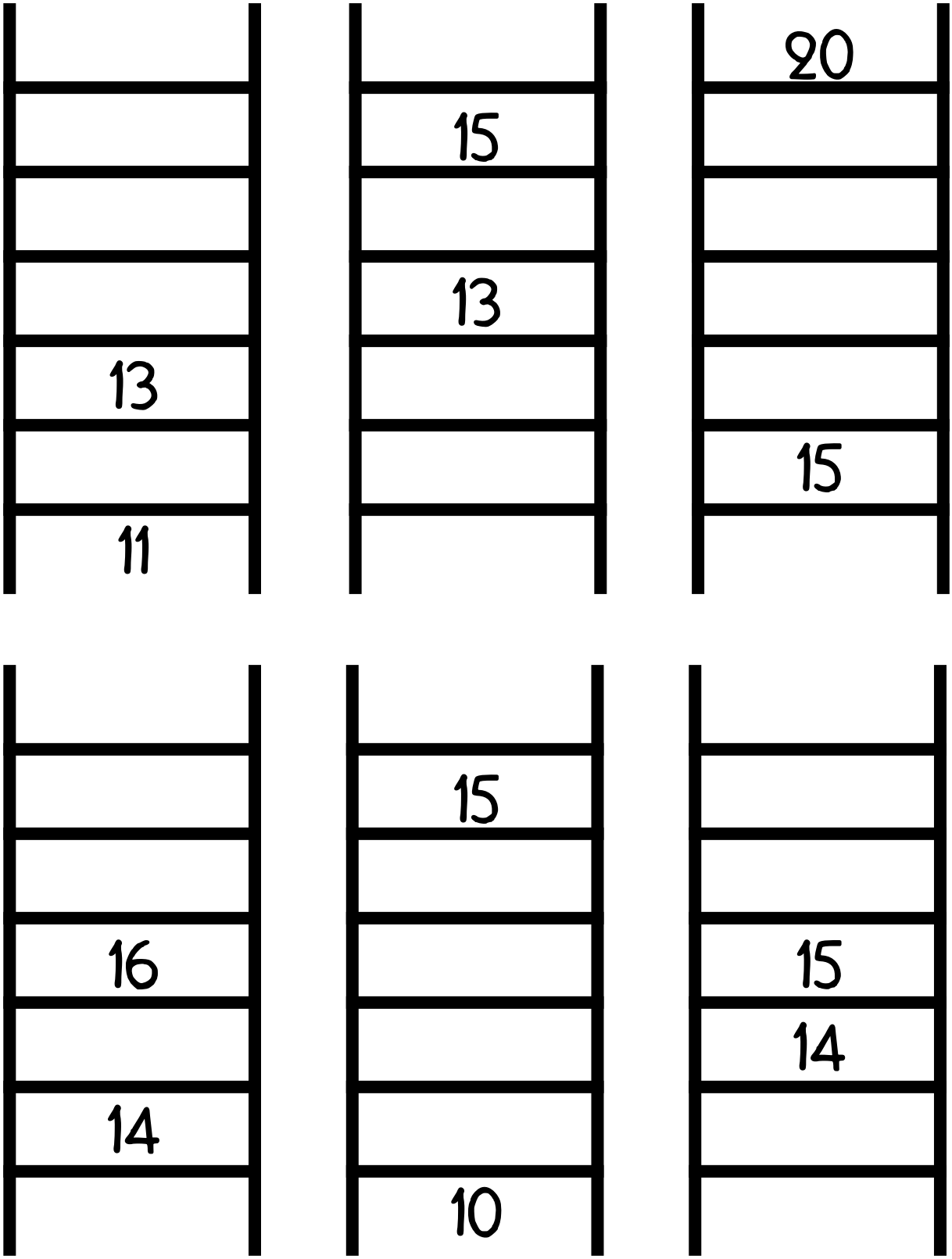

Copyright
Christina
Kanaria and
Galini Gala