Αριθμοί μέχρι το 10

Αναγνώριση

Πρόσθεση

Αφαίρεση

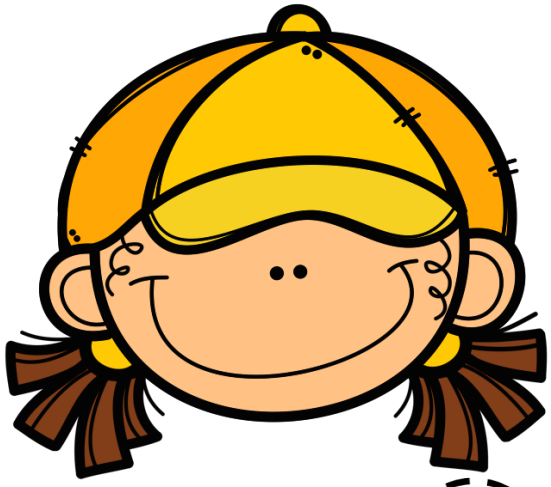

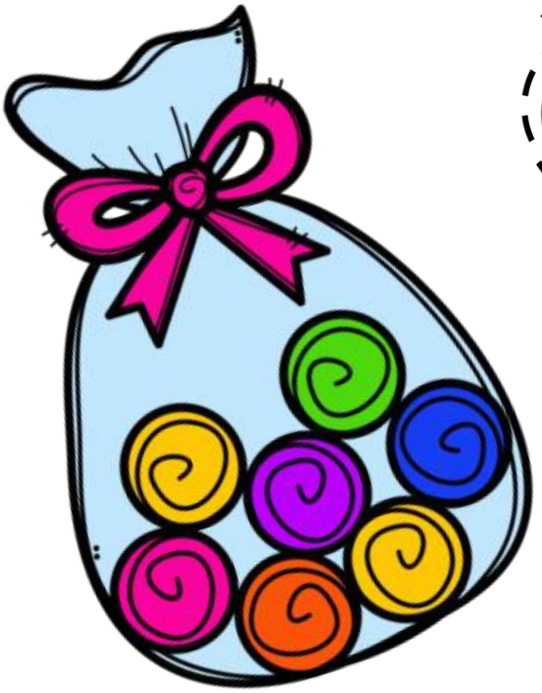

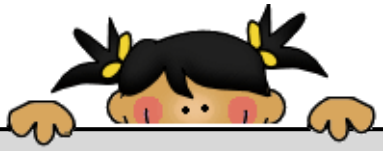

ΔΗΜΟΤΙΚΟ ΣΧΟΛΕΙΟ ……

Όνομα: _____ Τάξη: _____

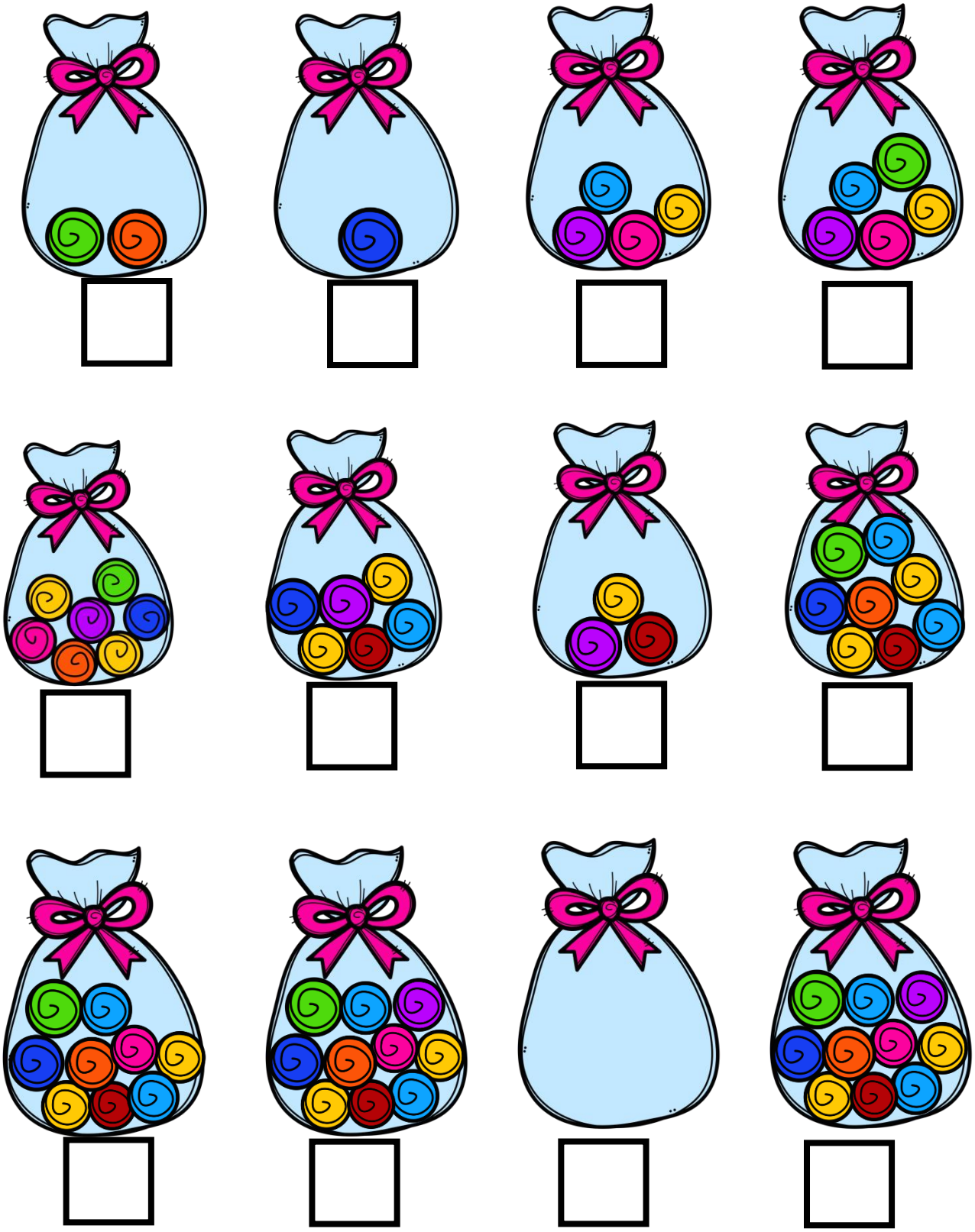

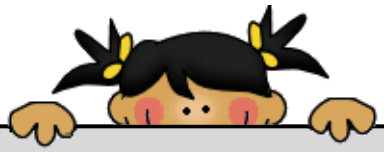

Πόσες καραμέλες έχει σε κάθε σακούλι;

ΔΗΜΟΤΙΚΟ ΣΧΟΛΕΙΟ ……

Όνομα: _____ Τάξη: _____

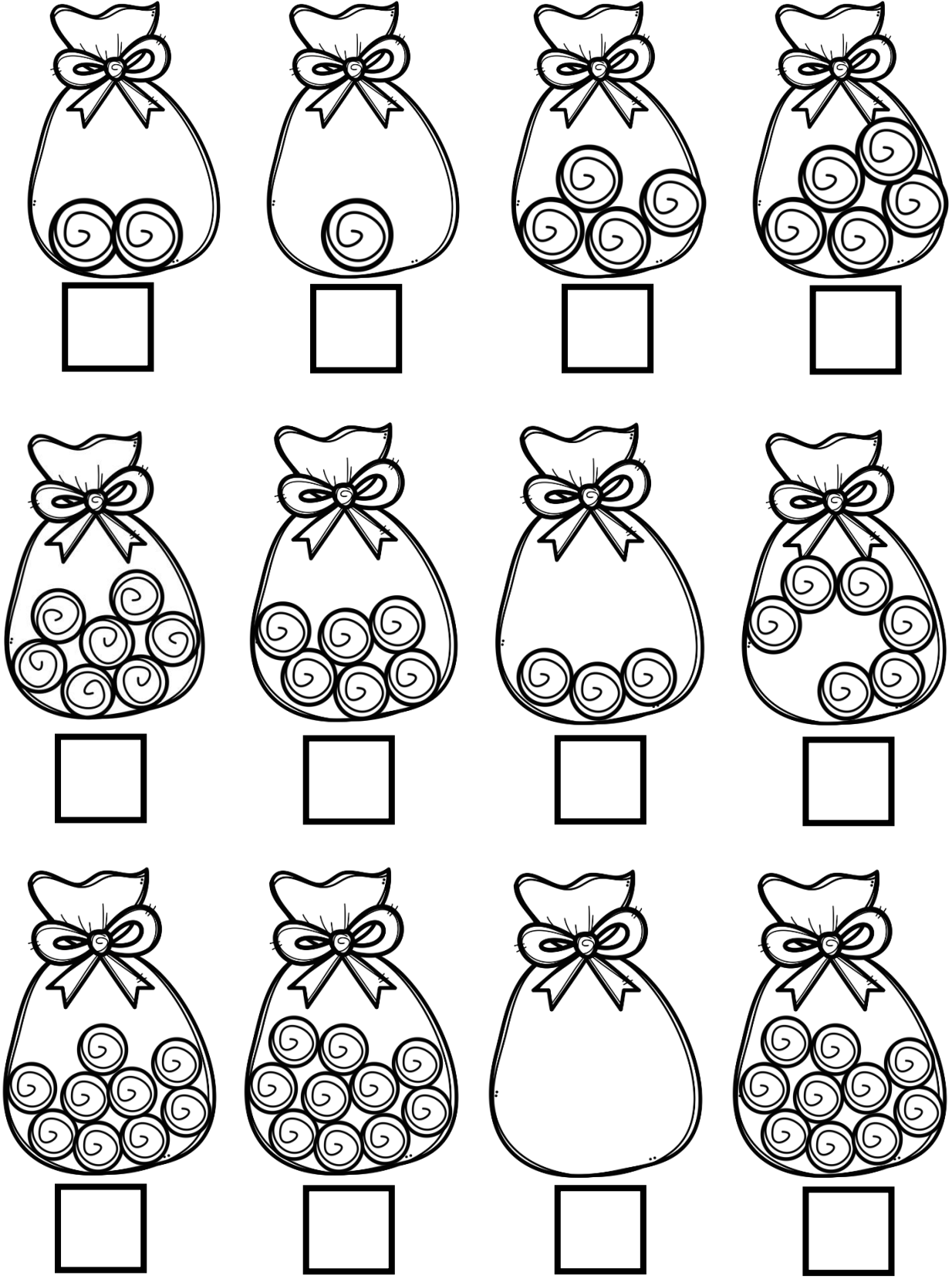

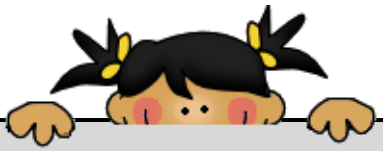

Πόσες καραμέλες έχει σε κάθε σακούλι;

ΔΗΜΟΤΙΚΟ ΣΧΟΛΕΙΟ ……

Όνομα: _____ Τάξη: _____

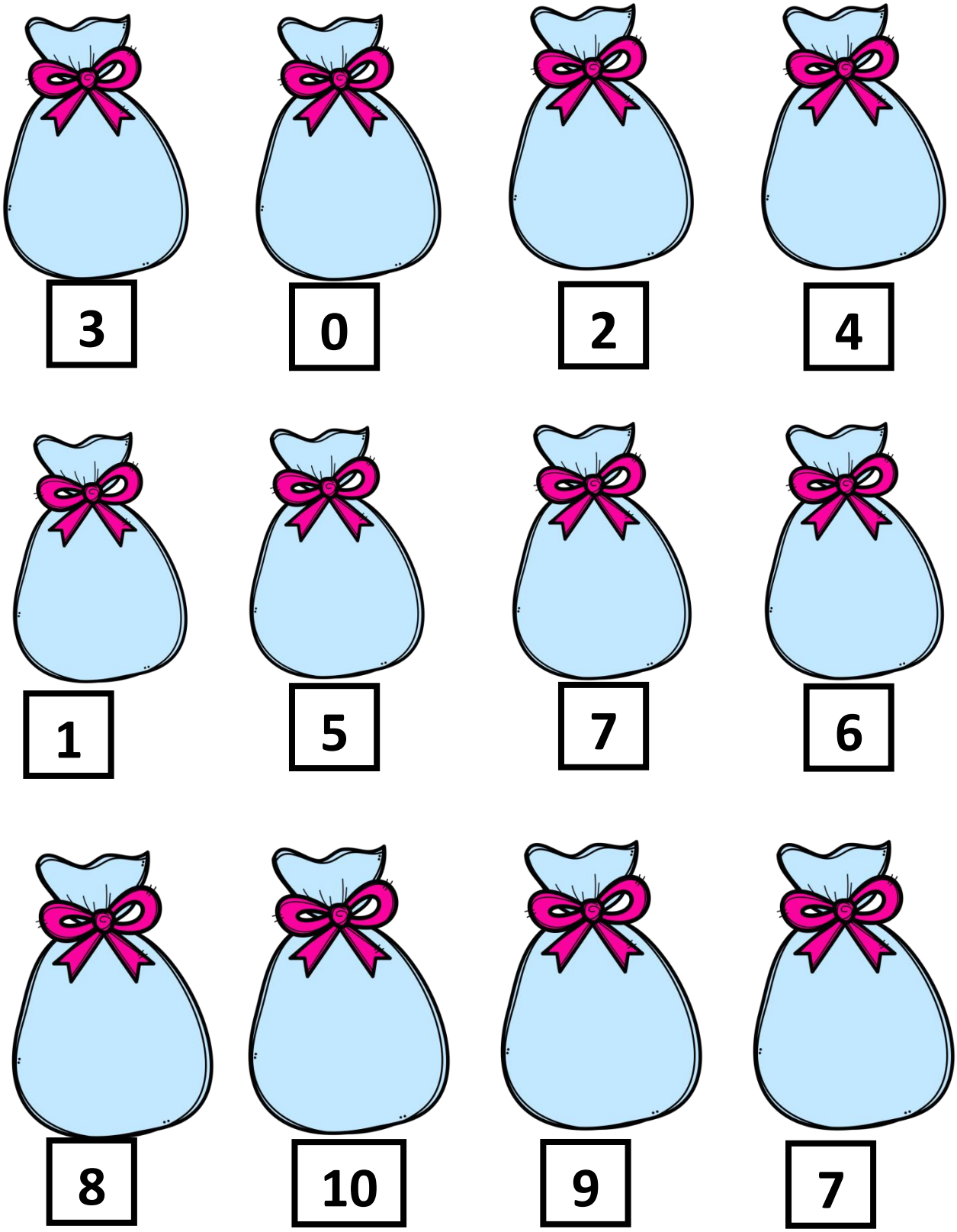

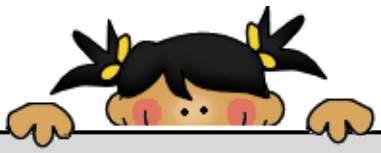

Ζωγράφισε τόσες καραμέλες σε κάθε σακούλι όσες λέει ο αριθμός.

ΔΗΜΟΤΙΚΟ ΣΧΟΛΕΙΟ ……

Όνομα: _____ Τάξη: _____

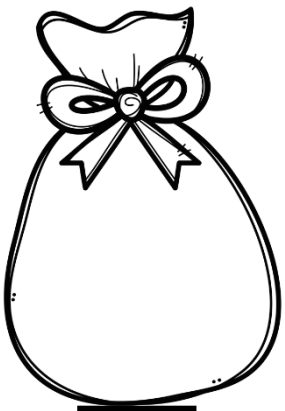

Ζωγράφισε τόσες καραμέλες σε κάθε σακούλι όσες λέει ο αριθμός.

3

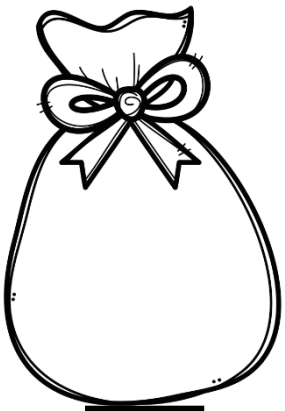

0

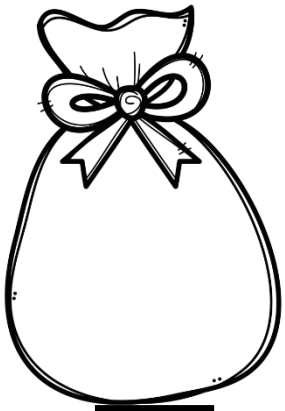

2

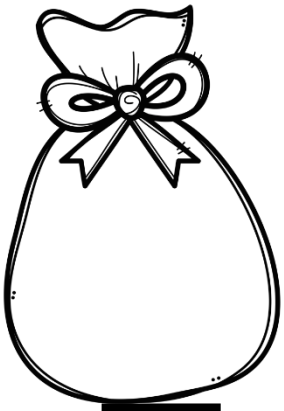

4

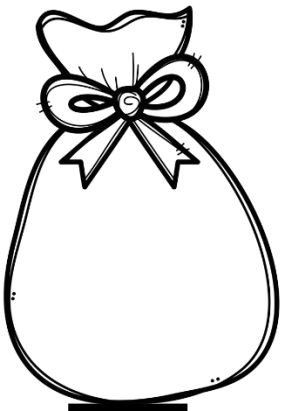

1

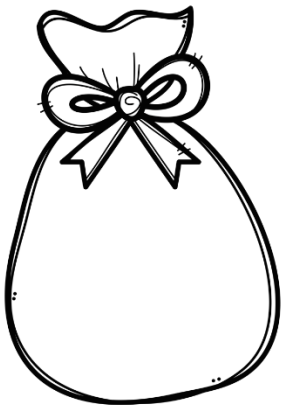

5

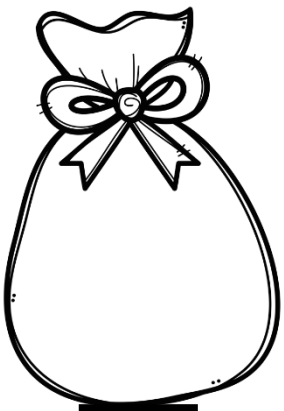

7

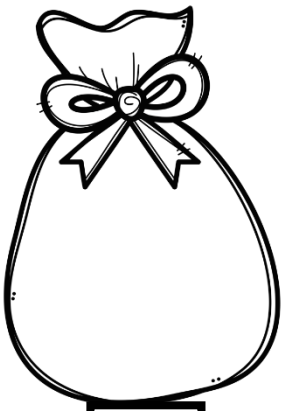

6

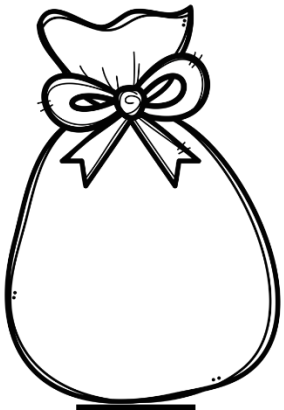

8

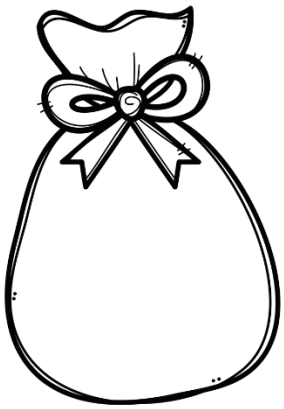

10

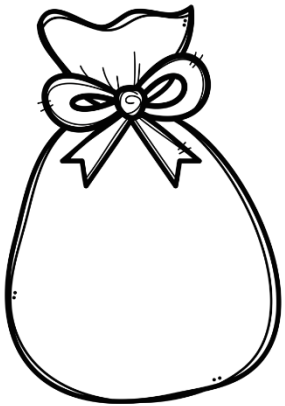

9

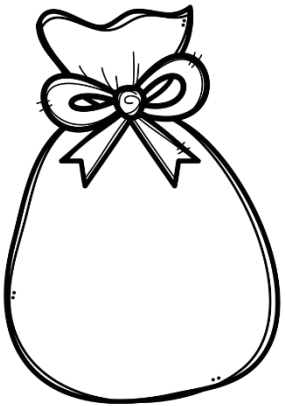

7

ΔΗΜΟΤΙΚΟ ΣΧΟΛΕΙΟ .....

Όνομα: _____ Τάξη: _____

Τα παιδιά αγόραζαν καραμελίτσες. Μελέτησε προσεκτικά τις εικόνες και γράψε μαθηματικές προτάσεις πρόσθεσης.

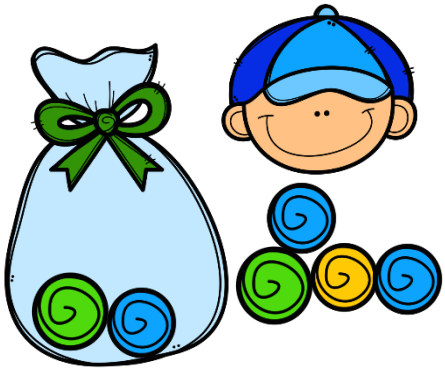

☐ + ☐ = ☐

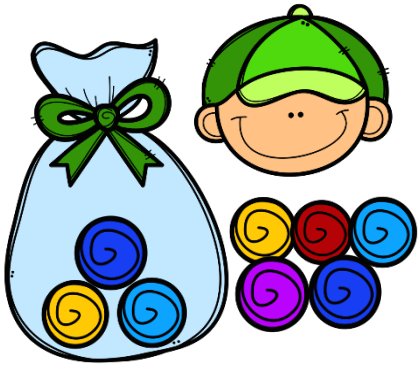

☐ + ☐ = ☐

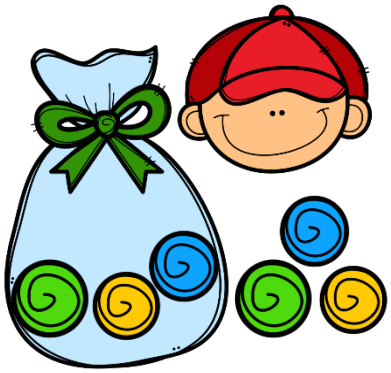

☐ + ☐ = ☐

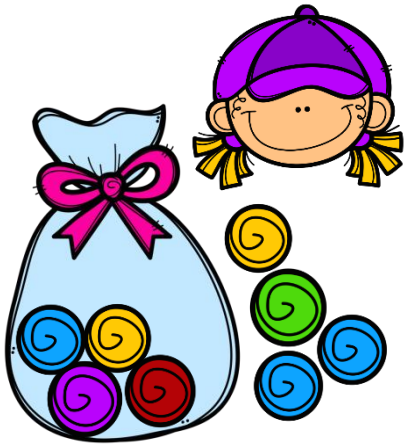

☐ + ☐ = ☐

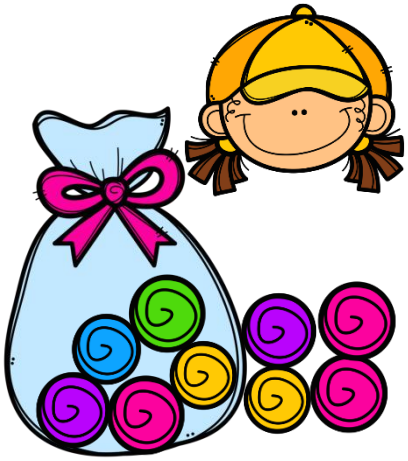

☐ + ☐ = ☐

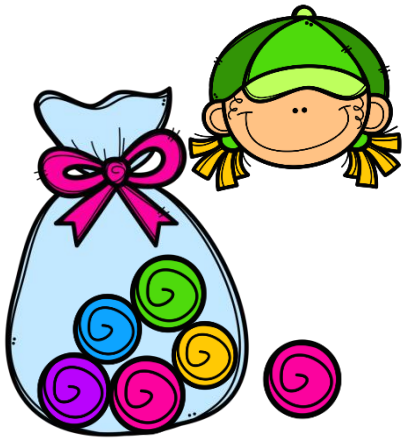

☐ + ☐ = ☐

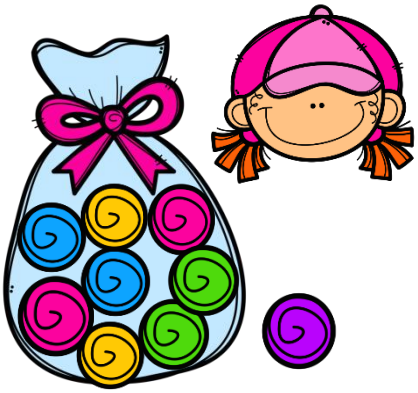

☐ + ☐ = ☐

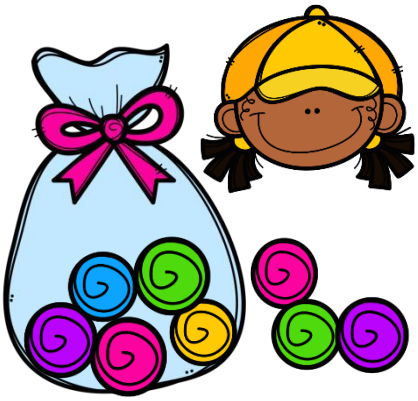

☐ + ☐ = ☐

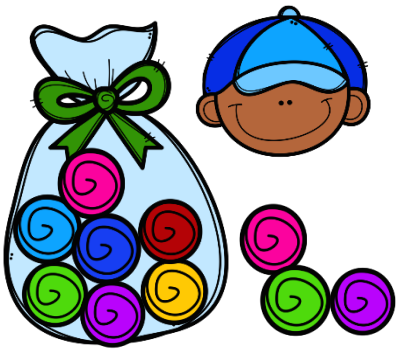

☐ + ☐ = ☐

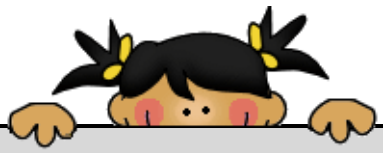

ΔΗΜΟΤΙΚΟ ΣΧΟΛΕΙΟ ……

Όνομα: _____ Τάξη: _____

Τα παιδιά αγόραζαν καραμελίτσες. Μελέτησε προσεκτικά τις εικόνες και γράψε μαθηματικές προτάσεις πρόσθεσης.

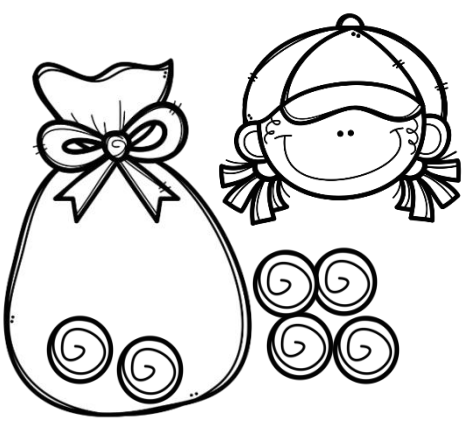

☐ + ☐ = ☐

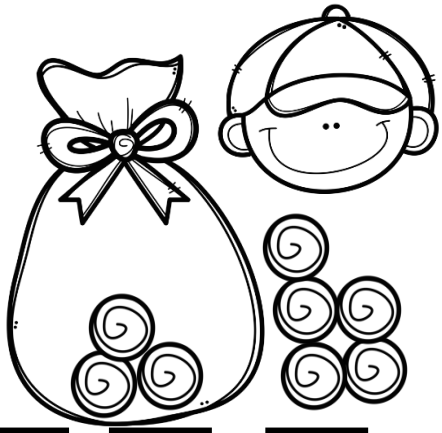

☐ + ☐ = ☐

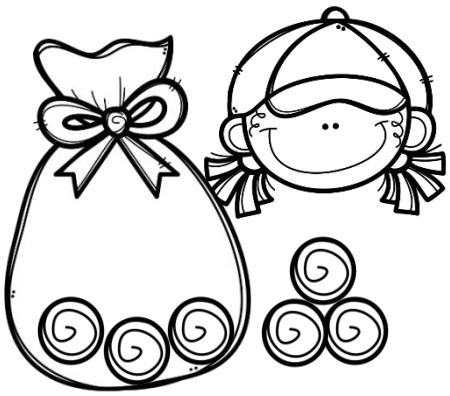

☐ + ☐ = ☐

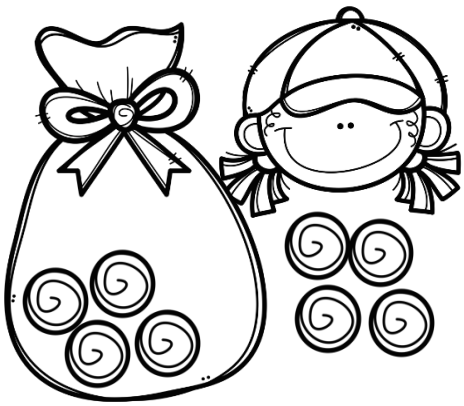

☐ + ☐ = ☐

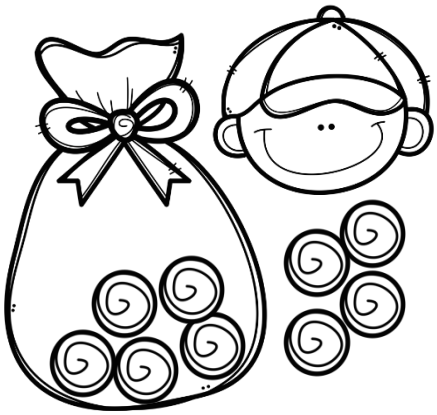

☐ + ☐ = ☐

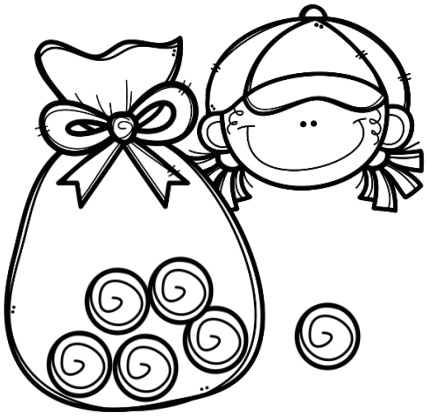

☐ + ☐ = ☐

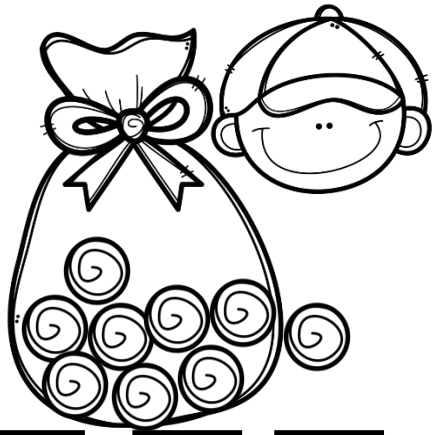

☐ + ☐ = ☐

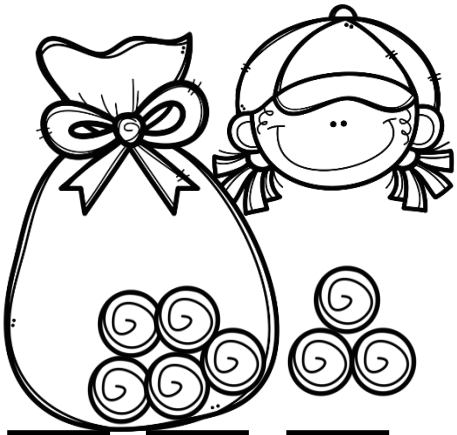

☐ + ☐ = ☐

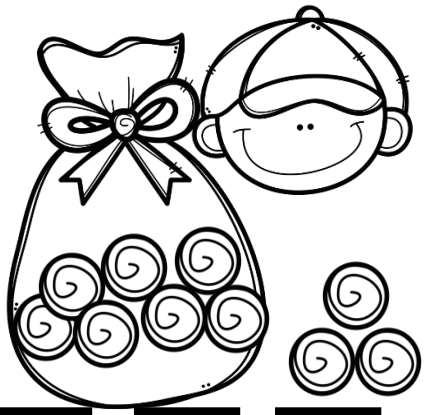

☐ + ☐ = ☐

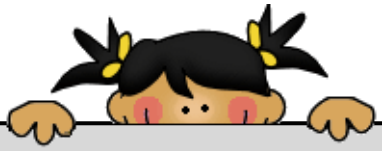

ΔΗΜΟΤΙΚΟ ΣΧΟΛΕΙΟ ……

Όνομα: _____ Τάξη: _____

Πόσες καραμέλες έφαγε το κάθε παιδί· Γράψε μαθηματικές προτάσεις αφαίρεσης.

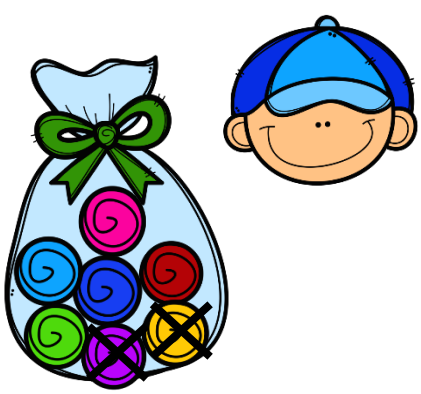

☐ - ☐ = ☐

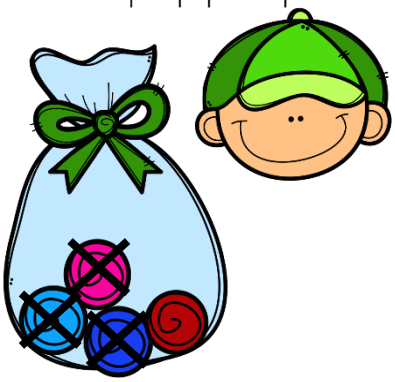

☐ - ☐ = ☐

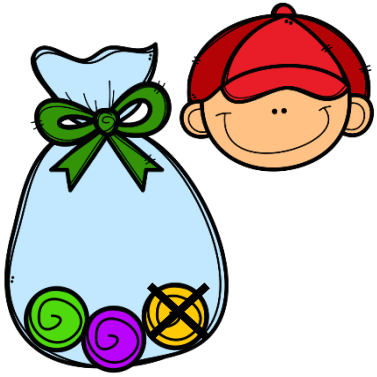

☐ - ☐ = ☐

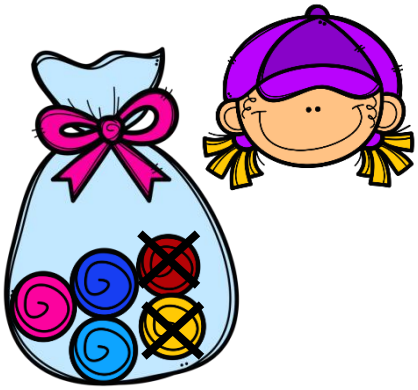

☐ - ☐ = ☐

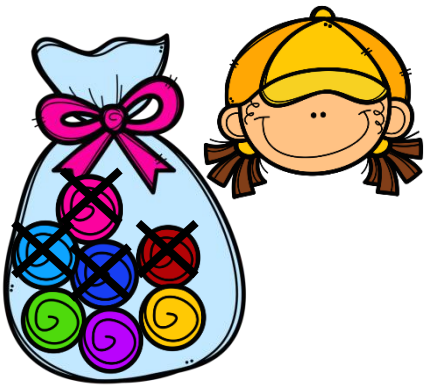

☐ - ☐ = ☐

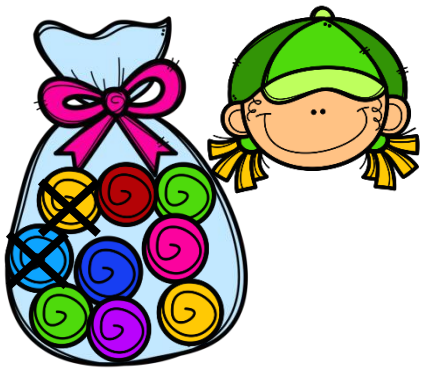

☐ - ☐ = ☐

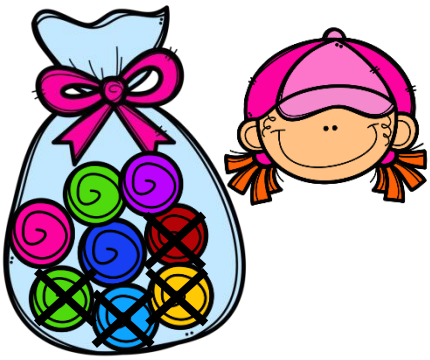

☐ - ☐ = ☐

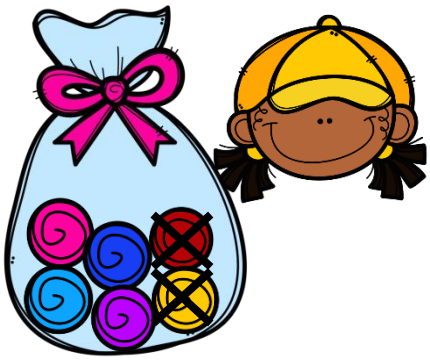

☐ - ☐ = ☐

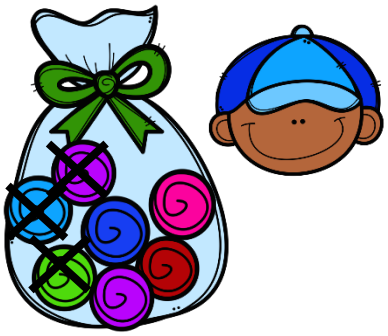

☐ - ☐ = ☐

ΔΗΜΟΤΙΚΟ ΣΧΟΛΕΙΟ ……

Όνομα: _____ Τάξη: _____

Πόσες καραμέλες έφαγε το κάθε παιδί· Γράψε μαθηματικές προτάσεις αφαίρεσης.

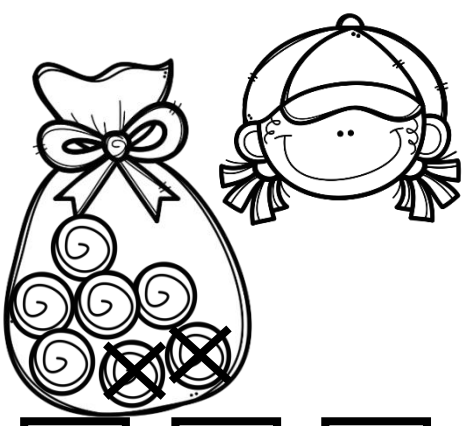

☐ - ☐ = ☐

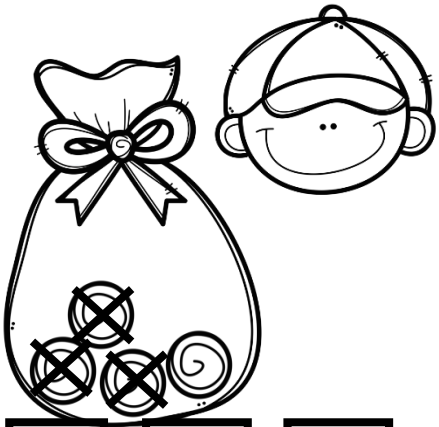

☐ - ☐ = ☐

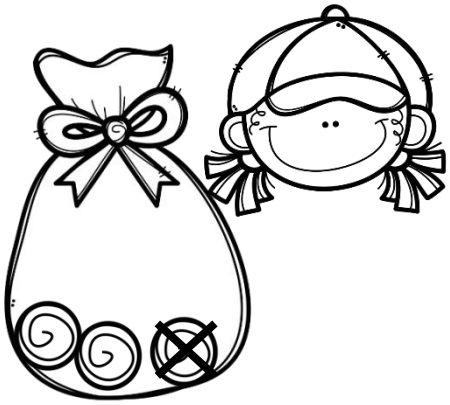

☐ - ☐ = ☐

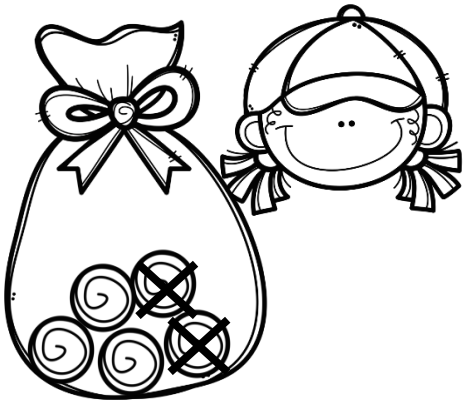

☐ - ☐ = ☐

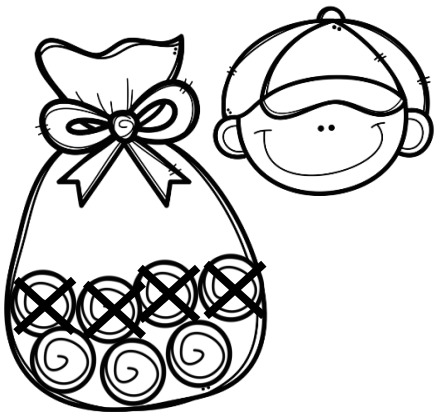

☐ - ☐ = ☐

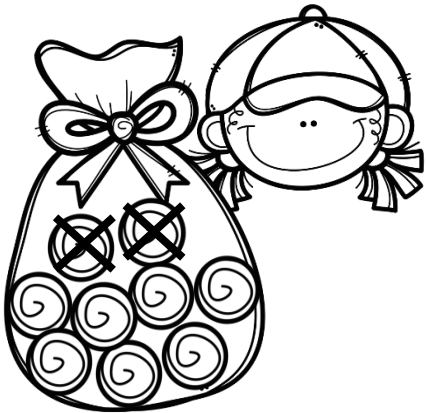

☐ - ☐ = ☐

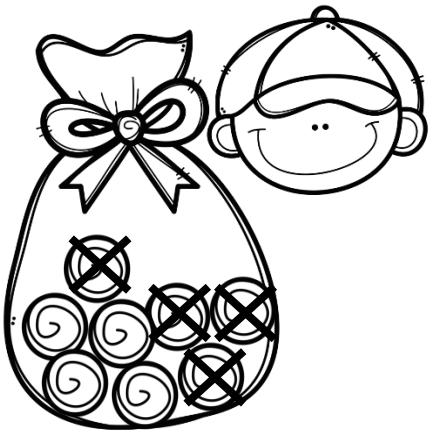

☐ - ☐ = ☐

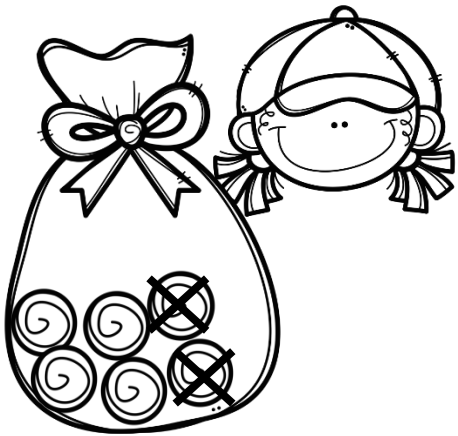

☐ - ☐ = ☐

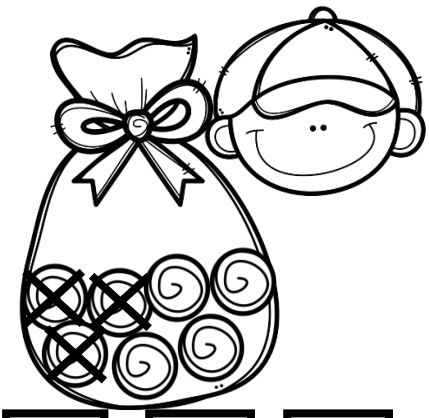

☐ - ☐ = ☐

CLIPART CREDITS

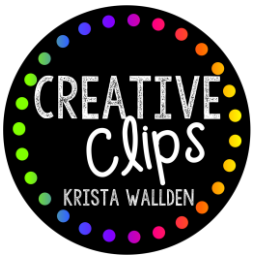